mobius

Math worksheet on *'Less Than or Greater Than with Alligators - Number Comparison to Alligator (Level 1)'*. Part of a broader unit on *'Coin Math Comparing - Intro'*

Learn online: app.mobius.academy/math/units/coin_math_compare_intro/

1

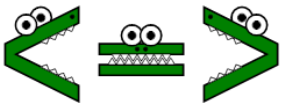

Which way would the alligator face to eat the larger number?

5 ? 3

a 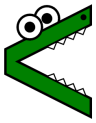

b 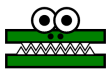

c 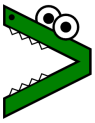

2

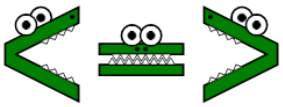

Which way would the alligator face to eat the larger number?

4 ? 2

a 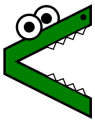

b 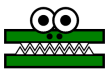

c 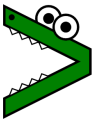

3

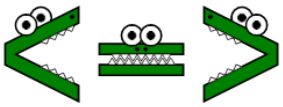

Which way would the alligator face to eat the larger number?

4 ? 6

a 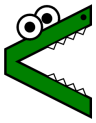

b 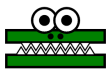

c 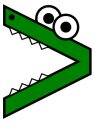

4

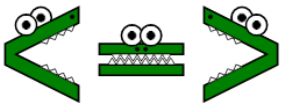

Which way would the alligator face to eat the larger number?

3 ? 3

a 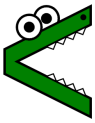

b 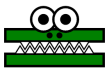

c 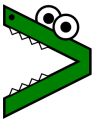

5

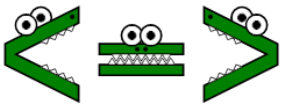

Which way would the alligator face to eat the larger number?

7 ? 7

a 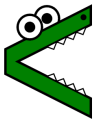

b 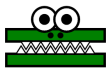

c 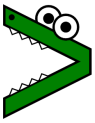

6

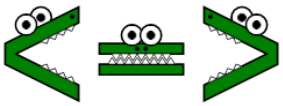

Which way would the alligator face to eat the larger number?

3 ? 5

a 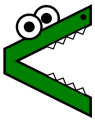

b 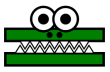

c 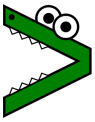

7

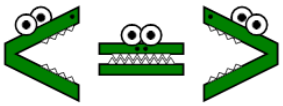

Which way would the alligator face to eat the larger number?

3 ? 1

a 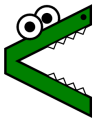

b 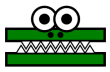

c 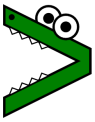

©Mobius Math Club