mobius

Math worksheet on *'Less Than or Greater Than with Alligators - Word Comparison to Alligator (Level 1)'*. Part of a broader unit on *'Coin Math Comparing - Intro'*

Learn online: app.mobius.academy/math/units/coin_math_compare_intro/

1

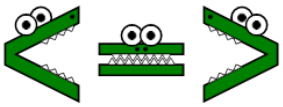

Which way would the alligator face to eat the larger number?

five ? three

a 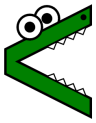

b 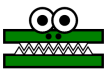

c 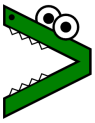

2

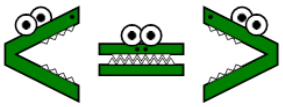

Which way would the alligator face to eat the larger number?

six ? eight

a 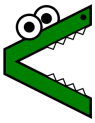

b 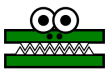

c 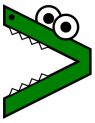

3

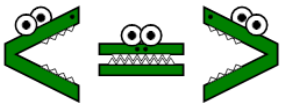

Which way would the alligator face to eat the larger number?

five ? seven

a 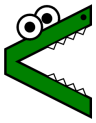

b 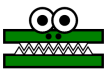

c 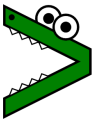

4

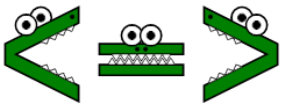

Which way would the alligator face to eat the larger number?

three ? one

a 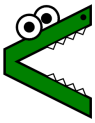

b 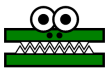

c 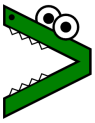

5

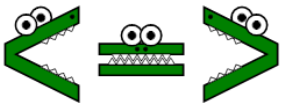

Which way would the alligator face to eat the larger number?

four ? four

a 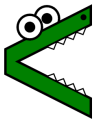

b 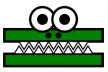

c 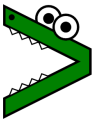

6

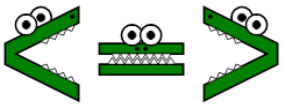

Which way would the alligator face to eat the larger number?

three ? five

a 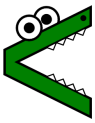

b 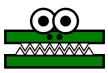

c 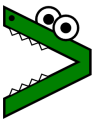

7

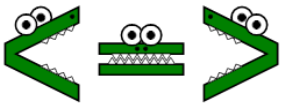

Which way would the alligator face to eat the larger number?

seven ? five

a 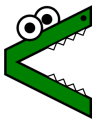

b 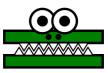

c 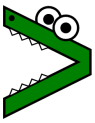

©Mobius Math Club