mobius

Math worksheet on *'Measurement Less or More - Length (metric) (Level 1)'*. Part of a broader unit on *'Measurement - Units Intro - Metric'*

Learn online: app.mobius.academy/math/units/measurement_unit_intro_metric/

1

Is thickness of a mobile phone thinner or thicker than 15 meters?

Is the given item thinner or thicker than the measurement

a	b
thicker	thinner

2

Is length of a basketball court shorter or longer than 29 kilometers?

Is the given item shorter or longer than the measurement

a	b
shorter	longer

3

Is length of a snowboard shorter or longer than 160 millimeters?

Is the given item shorter or longer than the measurement

a	b
longer	shorter

4

Is width of one cheerio shorter or longer than 1 millimeters?

Is the given item shorter or longer than the measurement

a	b
shorter	longer

5

Is height of a coffee mug shorter or taller than 15 millimeters?

Is the given item shorter or taller than the measurement

a	b
shorter	taller

6

Is width of a basketball court narrower or wider than 15 centimeters?

Is the given item narrower or wider than the measurement

a	b
wider	narrower

7

Is length of the Canada/USA border shorter or longer than 8,891 meters?

Is the given item shorter or longer than the measurement

a	b
shorter	longer

©Mobius Math Club