mobius

Math worksheet on *'Measurement Less or More - Time (metric) (Level 1)'*. Part of a broader unit on *'Measurement - Units Intro - Customary'*

Learn online: app.mobius.academy/math/units/measurement_unit_intro_customary/

1

Is time for a plane flight from New York to Paris shorter or longer than 7 minutes?

Is the given item shorter or longer than the measurement

a	b
shorter	longer

2

Is time to send a letter in the mail shorter or longer than 3 hours?

Is the given item shorter or longer than the measurement

a	b
longer	shorter

3

Is time for a decent runner to run the length of a football field shorter or longer than 25 minutes?

Is the given item shorter or longer than the measurement

a	b
longer	shorter

4

Is time for a plane flight from New York to Paris shorter or longer than 7 days?

Is the given item shorter or longer than the measurement

a	b
shorter	longer

5

Is time for a decent runner to run the length of a football field shorter or longer than 25 milliseconds?

Is the given item shorter or longer than the measurement

a	b
longer	shorter

6

Is time to drive across North America shorter or longer than 6 hours?

Is the given item shorter or longer than the measurement

a	b
shorter	longer

7

Is length of a theater play shorter or longer than 2 minutes?

Is the given item shorter or longer than the measurement

a	b
shorter	longer

©Mobius Math Club