mobius

Math worksheet on *'Measurement Less or More - Volume (metric) (Level 1)'*. Part of a broader unit on *'Measurement - Units Intro - Metric'*

Learn online: app.mobius.academy/math/units/measurement_unit_intro_metric/

1

Is volume of a large spoon of water smaller or bigger than 25 liters?

Is the given item smaller or bigger than the measurement

a	b
smaller	bigger

2

Is volume of one snowflake smaller or bigger than 1 microliters?

Is the given item smaller or bigger than the measurement

a	b
bigger	smaller

3

Is volume of a can of pop/soda smaller or bigger than 350 liters?

Is the given item smaller or bigger than the measurement

a	b
bigger	smaller

4

Is volume of a dessert spoon smaller or bigger than 1 milliliters?

Is the given item smaller or bigger than the measurement

a	b
smaller	bigger

5

Is volume of an Olympic swimming pool smaller or bigger than 2,500,000 milliliters?

Is the given item smaller or bigger than the measurement

a	b
bigger	smaller

6

Is volume of a water bottle smaller or bigger than 1 milliliters?

Is the given item smaller or bigger than the measurement

a	b
smaller	bigger

7

Is volume of a large takeout cup of coffee smaller or bigger than 340 liters?

Is the given item smaller or bigger than the measurement

a	b
smaller	bigger