mobius

Math worksheet on *'Patterning - Next in 3 Item Repeating Number Pattern (Level 2)'*. Part of a broader unit on *'Patterning - Number Patterns Intro'*

Learn online: app.mobius.academy/math/units/patterning_number_intro/

1

Find the term that would be next in this repeating pattern

8, 2, 3, 8, 2, 3, 8, 2, 3, ?

a	2	**b**	3
c	8		

2

Find the term that would be next in this repeating pattern

4, 2, 6, 4, 2, 6, 4, 2, 6, 4, ?

a	6	**b**	2
c	4		

3

Find the term that would be next in this repeating pattern

1, 6, 5, 1, 6, 5, 1, 6, 5, ?

a	6	**b**	5
c	1		

4

Find the term that would be next in this repeating pattern

1, 6, 9, 1, 6, 9, 1, 6, 9, ?

a	6	**b**	9
c	1		

5

Find the term that would be next in this repeating pattern

6, 7, 8, 6, 7, 8, 6, 7, 8, 6, ?

a	7	**b**	6
c	8		

6

Find the term that would be next in this repeating pattern

2, 9, 1, 2, 9, 1, 2, 9, 1, ?

a	2	**b**	1
c	9		

7

Find the term that would be next in this repeating pattern

0, 5, 8, 0, 5, 8, 0, 5, 8, 0, ?

a	5	**b**	8
c	0		

©Mobius Math Club