mobius

Math worksheet on *'Patterning - Next in 3 Item Repeating Shape Pattern (Level 1)'*. Part of a broader unit on *'Patterning - Visual Patterns Basics'*

Learn online: app.mobius.academy/math/units/patterning_visual_basics/

1 Find the item that would be next in this pattern

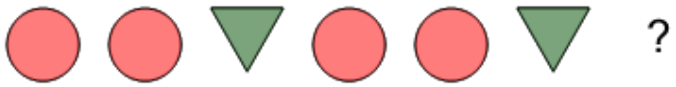

a

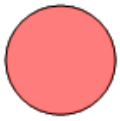

b

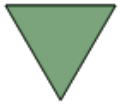

2 Find the item that would be next in this pattern

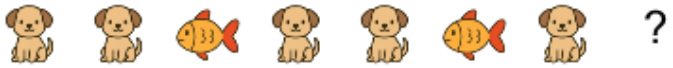

a

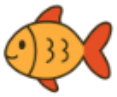

b

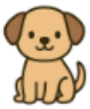

3 Find the item that would be next in this pattern

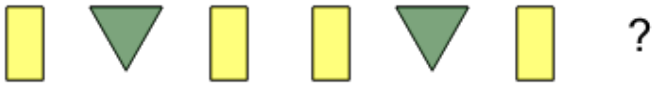

a

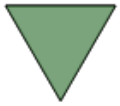

b

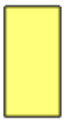

4 Find the item that would be next in this pattern

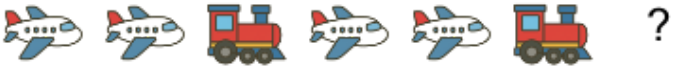

a

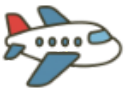

b

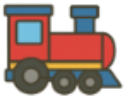