Mobius Math Club Name:_____

Math worksheet on *'Patterning - Concept Intro - Type to Picture (Level 1)'*. Part of a broader unit on *'Patterning - Number Patterns Intro'*

Learn online: app.mobius.academy/math/units/patterning_number_intro/

1 Which image shows a increasing pattern — Increasing (Arithmetic)

a

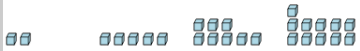

b

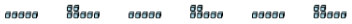

2 Which image shows a place value pattern — Place Value

a

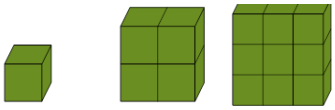

b

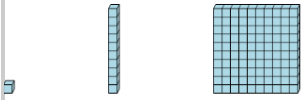

3 Which image shows a repeating pattern — Repeating

a

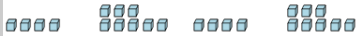

b

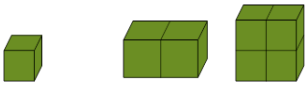

4 Which image shows a decreasing pattern — Decreasing (Arithmetic)

a

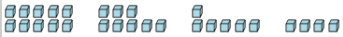

b

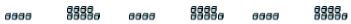