Math worksheet on *'Patterning - Rule for 2 Item Repeating Shape Pattern (Level 1)'*. Part of a broader unit on *'Patterning - Visual Patterns Intro'*

Learn online: app.mobius.academy/math/units/patterning_visual_intro/

**1**

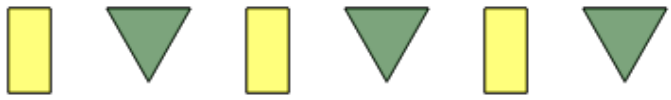

Choose the rule that describes this pattern

**a** yellow rectangle, green triangle, then repeat

**b** yellow rectangle, red circle, yellow rectangle, then repeat

**2**

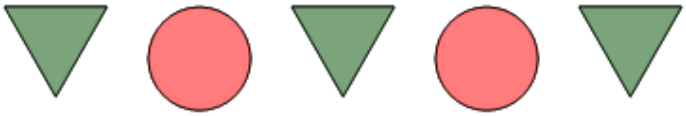

Choose the rule that describes this pattern

**a** red circle, yellow rectangle, green triangle, then repeat

**b** green triangle, red circle, then repeat

**3**

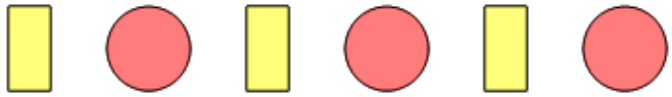

Choose the rule that describes this pattern

**a** blue square, blue square, yellow rectangle, then repeat

**b** yellow rectangle, red circle, then repeat

**4**

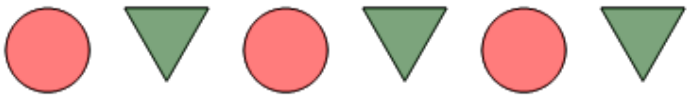

Choose the rule that describes this pattern

**a** yellow rectangle, green triangle, red circle, then repeat

**b** red circle, green triangle, then repeat

**5**

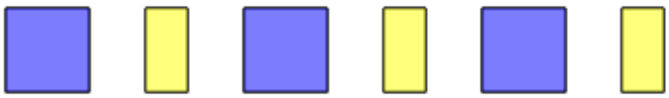

Choose the rule that describes this pattern

**a** blue square, green triangle, red circle, then repeat

**b** blue square, yellow rectangle, then repeat

**6**

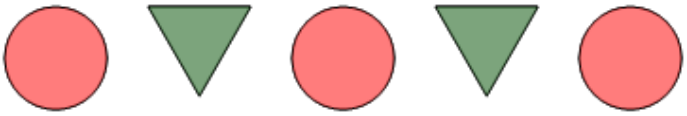

Choose the rule that describes this pattern

**a** green triangle, red circle, blue square, then repeat

**b** red circle, green triangle, then repeat

**7**

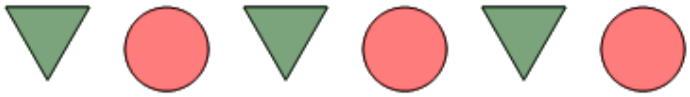

Choose the rule that describes this pattern

**a** green triangle, yellow rectangle, red circle, then repeat

**b** green triangle, red circle, then repeat