Math worksheet on *'Patterning - Term Value for 2 Item Repeating Shape Pattern (Level 1)'*. Part of a broader unit on *'Patterning - Visual Patterns Intro'*

Learn online: app.mobius.academy/math/units/patterning_visual_intro/

1 What shape will be at n=8 in this pattern

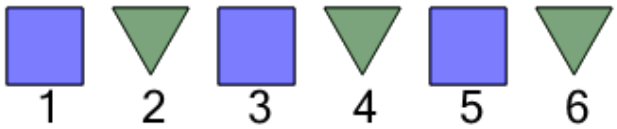

a

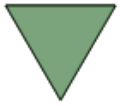

b

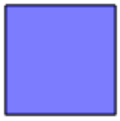

2 What shape is the 4th (n=4) in this pattern

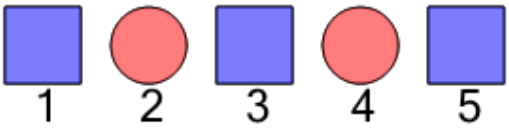

a

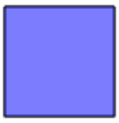

b

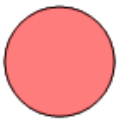

3 What shape will be at n=6 in this pattern

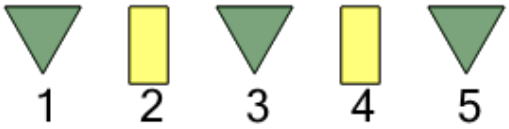

a

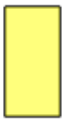

b

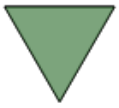

4 What shape will be at n=6 in this pattern

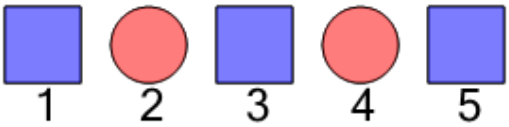

a

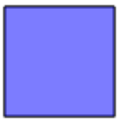

b

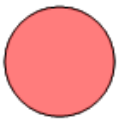

5 What shape is the 4th (n=4) in this pattern

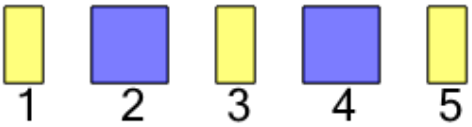

a

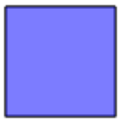

b

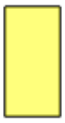

6 What shape will be at n=7 in this pattern

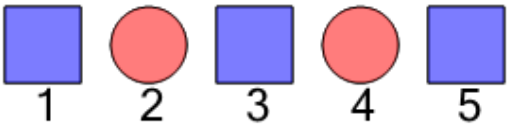

a

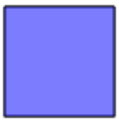

b

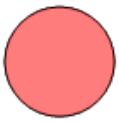

7 What shape will be at n=6 in this pattern

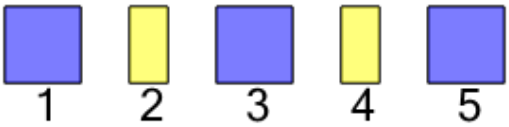

a

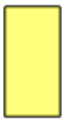

b

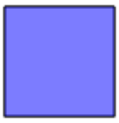

©Mobius Math Club