Mobius Math Academy Name:_____

Math worksheet on *'Percent of a number (10% multiples) - Picture Question (Level 2)'*. Part of a broader unit on *'Percentages - Intro'*

Learn online: app.mobius.academy/math/units/percentages_intro/

1 What would a 70% tip be?

Meal...$40

Tip(70%)...$?

a	b	c
29	3	280
d	**e**	**f**
28	0	1

2 What would a 60% tip be?

Meal...$60

Tip(60%)...$?

a	b	c
3,600	41	4
d	**e**	**f**
360	1	36

3 What would a 70% tip be?

Meal...$20

Tip(70%)...$?

a	b	c
14	1,400	17
d	**e**	**f**
140	1	18

4 What would a 80% tip be?

Meal...$70

Tip(80%)...$?

a	b	c
2	5,600	6
d	**e**	**f**
56	61	62

5 What would a 60% tip be?

Meal...$10

Tip(60%)...$?

a	b	c
10	11	6
d	**e**	**f**
600	1	8

6 What would a 40% tip be?

Meal...$80

Tip(40%)...$?

a	b	c
1	3	32
d	**e**	**f**
34	36	0

7 What would a 90% tip be?

Meal...$20

Tip(90%)...$?

a	b	c
2	1,800	18
d	**e**	**f**
1	25	26