Mobius Math Club Name:_____

mobius

Math worksheet on *'Percent of a number (5%) - Picture Question (Level 2)'*. Part of a broader unit on *'Percentages - Intro'*

Learn online: app.mobius.academy/math/units/percentages_intro/

1 What would a 5% tip be?

Meal...$100

Tip(5%)...$?

a	b	c
5.5	1	5.1
d	**e**	**f**
50	5.2	5

2 What would a 5% tip be?

Meal...$80

Tip(5%)...$?

a	b	c
0.4	4.4	40
d	**e**	**f**
0.8	4	4.5

3 What would a 5% tip be?

Meal...$80

Tip(5%)...$?

a	b	c
0.4	0.9	40
d	**e**	**f**
0.8	4	4.2

4 What would a 5% tip be?

Meal...$80

Tip(5%)...$?

a	b	c
4	40	4.3
d	**e**	**f**
0.9	400	4.2

5 What would a 5% tip be?

Meal...$100

Tip(5%)...$?

a	b	c
5.2	5.4	5.5
d	**e**	**f**
5	5.1	1.1

6 What would a 5% tip be?

Meal...$80

Tip(5%)...$?

a	b	c
4.5	0.9	4
d	**e**	**f**
4.3	40	4.2

7 What would a 5% tip be?

Meal...$60

Tip(5%)...$?

a	b	c
3.4	30	3.2
d	**e**	**f**
3	0.6	0.7

©Mobius Academy