Math worksheet on *'Percent change in a shrinking number (5% multiples) (Level 2)'*. Part of a broader unit on *'Percentages - Advanced'*

Learn online: app.mobius.academy/math/units/percentages_advanced/

1 What percent did the number change by?

60 shrinks to 15

a	b	c	d	e	f
-50%	-65%	-60%	-36%	-75%	-45%

2 What percent did the number change by?

80 shrinks to 4

a	b	c	d	e	f
-44%	-65%	-100%	-90%	-110%	-95%

3 What percent did the number change by?

100 shrinks to 5

a	b	c	d	e	f
-38%	-119%	-65%	-110%	-92%	-95%

4 What percent did the number change by?

80 shrinks to 52

a	b	c	d	e	f
-30%	-10%	-50%	-45%	-40%	-35%

5 What percent did the number change by?

20 shrinks to 3

a	b	c	d	e	f
-75%	-85%	-58%	-31%	-49%	-105%

6 What percent did the number change by?

60 shrinks to 33

a	b	c	d	e	f
-50%	-21%	-40%	-54%	-15%	-45%

7 What percent did the number change by?

100 shrinks to 75

a	b	c	d	e	f
-5%	-25%	0%	-35%	-15%	-4%

©Mobius Math Club