Math worksheet on *'Length of a Line on a Grid - 4 Segment, 4 Labelled (Regular) - To Shape (Level 1)'*. Part of a broader unit on *'Perimeter Intro'*

Learn online: app.mobius.academy/math/units/perimeter_intro/

1

Find the line that has a length of 12 on the grid of 1x1 squares

a

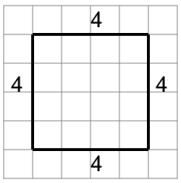

b

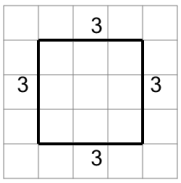

2

Find the line that has a length of 14 on the grid of 1x1 squares

a

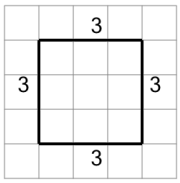

b

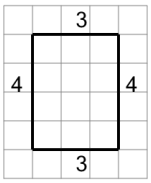

3

Find the line that has a length of 14 on the grid of 1x1 squares

a

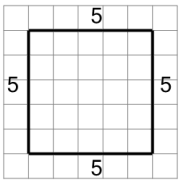

b

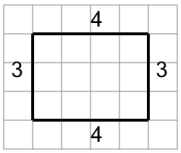

4

Find the line that has a length of 18 on the grid of 1x1 squares

a

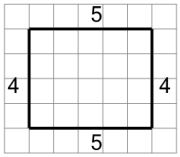

b

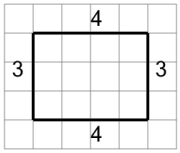

5

Find the line that has a length of 18 on the grid of 1x1 squares

a

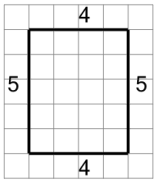

b

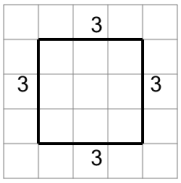

6

Find the line that has a length of 20 on the grid of 1x1 squares

a

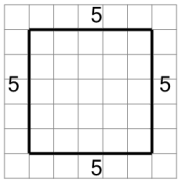

b

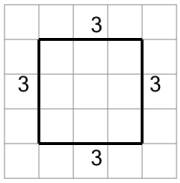

©Mobius Math Club