Math worksheet on *'Perimeter of a Shape on a Grid - Longest Perimeter, Either Shape (Level 1)'*. Part of a broader unit on *'Perimeter Intro'*

Learn online: app.mobius.academy/math/units/perimeter_intro/

1

Which shape on the 1x1 grid has the longest perimeter?

a

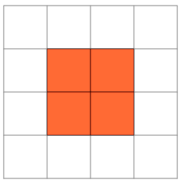

b

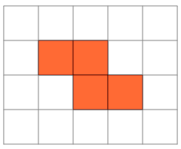

2

Which shape on the 1x1 grid has the longest perimeter?

a

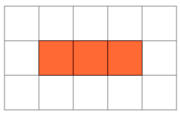

b

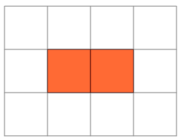

3

Which shape on the 1x1 grid has the longest perimeter?

a

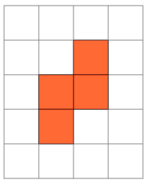

b

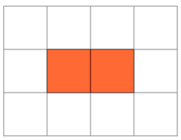

4

Which shape on the 1x1 grid has the longest perimeter?

a

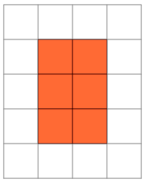

b

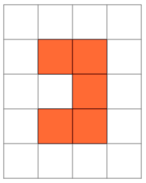

5

Which shape on the 1x1 grid has the longest perimeter?

a

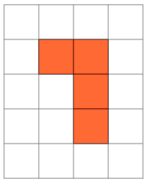

b

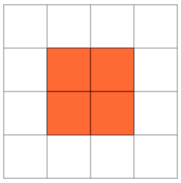

6

Which shape on the 1x1 grid has the longest perimeter?

a

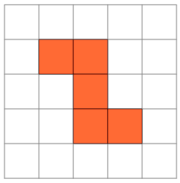

b

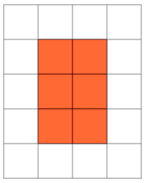

7

Which shape on the 1x1 grid has the longest perimeter?

a

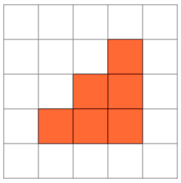

b

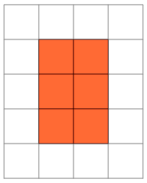

©Mobius Math Club