mobius

Math worksheet on *'Pi - Definition to Name - First Time (Level 2)'*. Part of a broader unit on *'Geometry - Circle Concepts - Intro'*

Learn online: app.mobius.academy/math/units/geometry_circles_concept_intro/

1

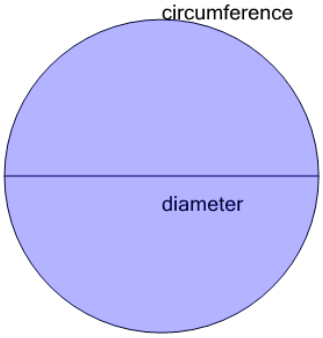

What is the name for the ratio of a circle's circumference to its diameter?

a Portal	**b** Pi
c Pontificate	**d** Pegasus

2

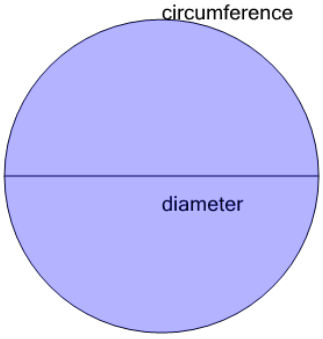

What is the name for the ratio of a circle's circumference to its diameter?

a Pi	**b** Pixar
c Postulate	**d** Practice

3

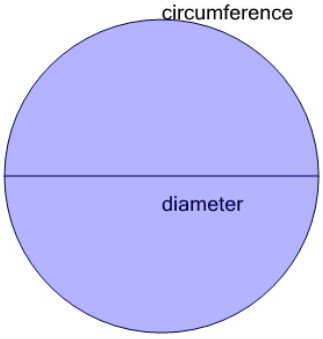

What is the name for the ratio of a circle's circumference to its diameter?

a Pi	**b** Pastrami
c Pizza	**d** Parallel

4

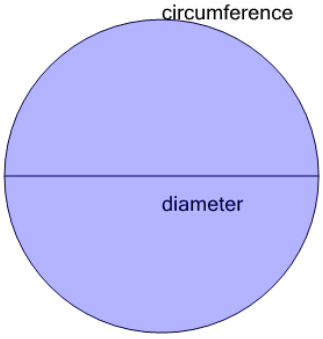

What is the name for the ratio of a circle's circumference to its diameter?

a Portal	**b** Pixar
c Pastrami	**d** Pi

5

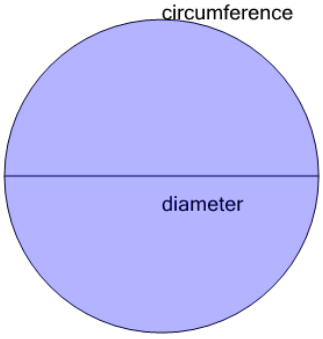

What is the name for the ratio of a circle's circumference to its diameter?

a Pi	**b** Parallel
c Portal	**d** Pixar

6

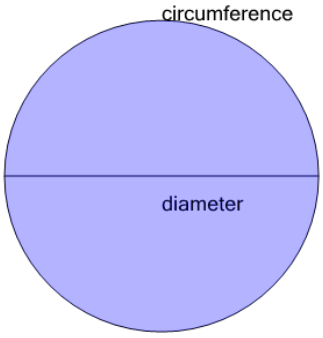

What is the name for the ratio of a circle's circumference to its diameter?

a Practice	**b** Pixar
c Pi	**d** Pizza

7

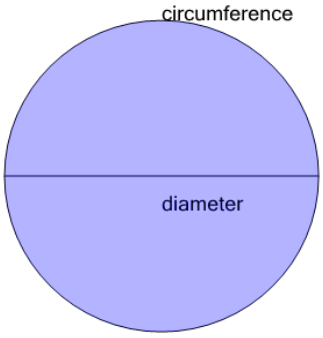

What is the name for the ratio of a circle's circumference to its diameter?

a Postulate	**b** Practice
c Pi	**d** Portal