Math worksheet on *'Picture Numbers - Adding - Picture to Number (Level 1)'*. Part of a broader unit on *'Picture Numbers - Addition Intro'*

Learn online: app.mobius.academy/math/units/picture_numbers_addition_intro/

1

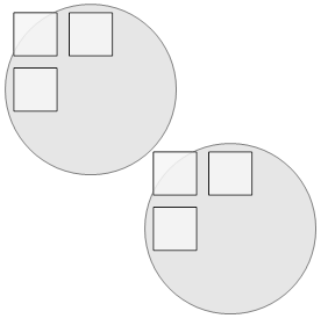

How many white squares are there?

a	b	c
10	4	6
d	**e**	**f**
9	8	3

2

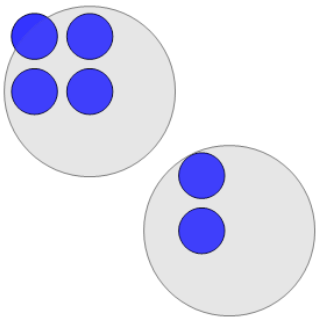

How many blue circles are there?

a	b	c
4	6	2
d	**e**	**f**
10	9	3

3

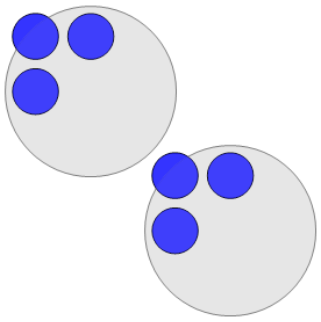

How many blue circles are there?

a	b	c
10	1	2
d	**e**	**f**
8	4	6

4

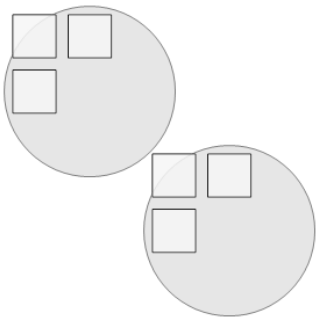

How many white squares are there?

a	b	c
6	10	2
d	**e**	
8	1	

5

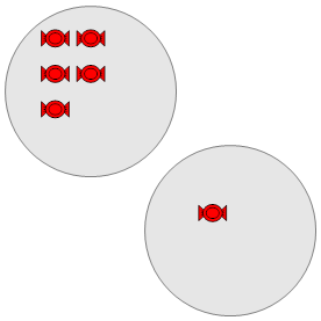

How many red candies are there?

a	b	c
2	4	9
d	**e**	**f**
1	6	8

6

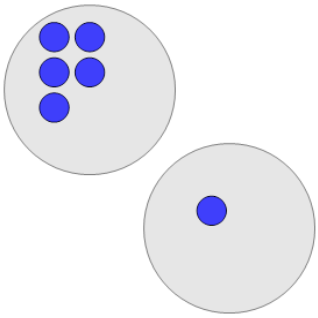

How many blue circles are there?

a	b	c
9	2	8
d	**e**	**f**
3	10	6

7

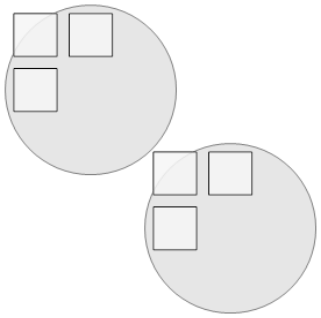

How many white squares are there?

a	b	c
6	4	3
d	**e**	**f**
9	1	8

©Mobius Math Club