Mobius Math Club Name:_____

Math worksheet on *'Picture Numbers - Adding - Picture to Number (Level 3)'*. Part of a broader unit on *'Picture Numbers - Addition and Subtraction'*

Learn online:

app.mobius.academy/math/units/picture_numbers_addition_subtraction_practice/

1

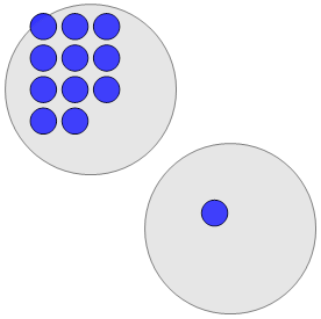

How many blue circles are there?

a	b	c
12	10	14
d	**e**	**f**
16	7	15

2

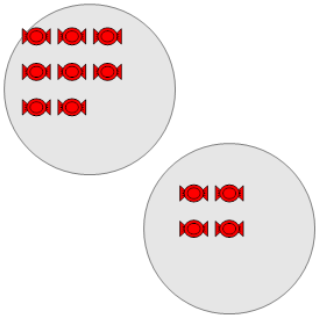

How many red candies are there?

a	b	c
10	7	12
d	**e**	
8	14	

3

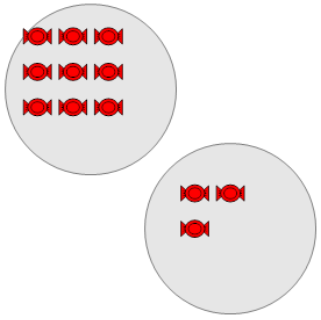

How many red candies are there?

a	b	c
12	8	9
d	**e**	**f**
14	16	10

4

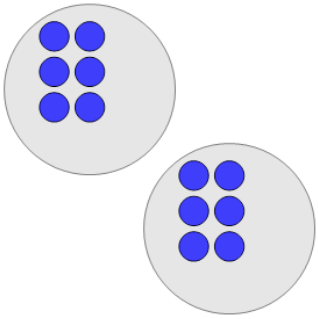

How many blue circles are there?

a	b	c
9	12	15
d	**e**	**f**
14	8	16

5

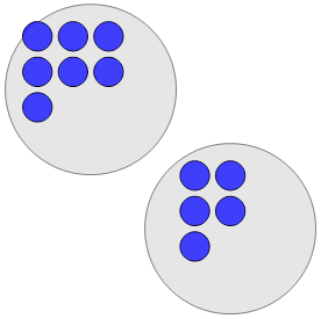

How many blue circles are there?

a	b	c
12	8	15
d	**e**	**f**
9	10	7

6

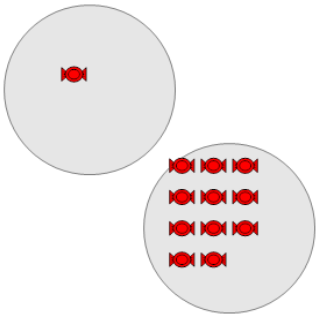

How many red candies are there?

a	b	c
14	8	15
d	**e**	
9	12	

7

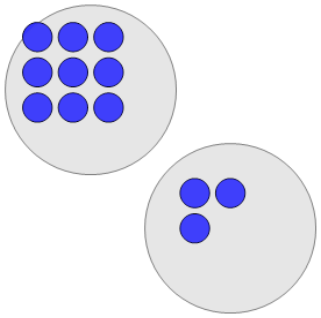

How many blue circles are there?

a	b	c
16	15	12
d	**e**	**f**
10	14	8

©Mobius Math Club