Math worksheet on *'Picture Numbers - Counting - Number to Picture (Level 3)'*. Part of a broader unit on *'Picture Numbers - Addition and Subtraction'*

Learn online:

app.mobius.academy/math/units/picture_numbers_addition_subtraction_practice/

1 Which picture shows this many blue circles?

12

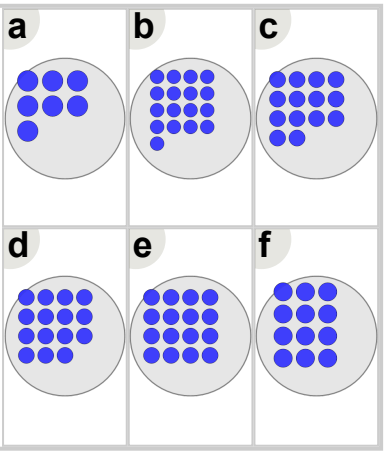

2 Which picture shows this many blue circles?

10

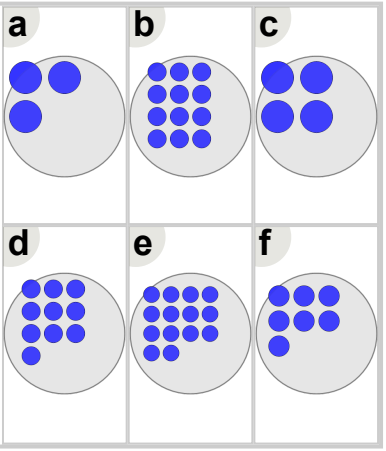

3 Which picture shows this many white squares?

7

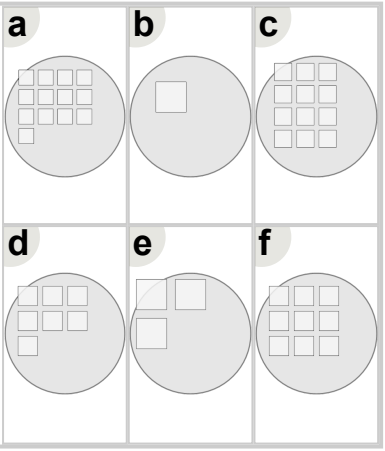

4 Which picture shows this many blue circles?

9

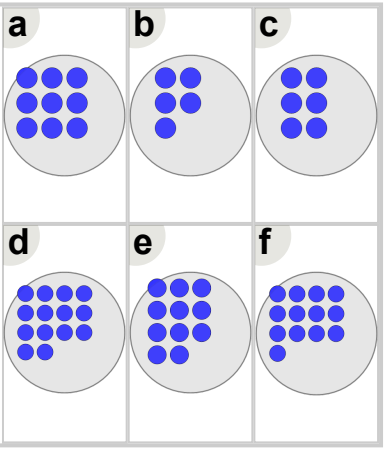

5 Which picture shows this many red candies?

4

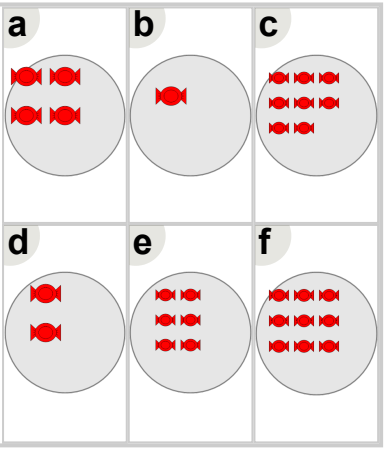

6 Which picture shows this many white squares?

8

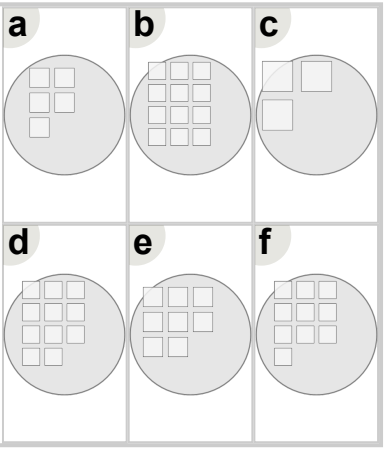

7 Which picture shows this many blue circles?

6

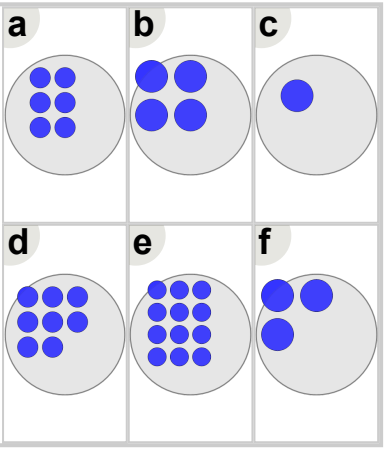

©Mobius Math Club