Mobius Math Academy Name:_____

Math worksheet on *'Picture Numbers - Counting - Picture (Random) to Word (Level 1)'*. Part of a broader unit on *'Picture Numbers - Addition Intro'*

Learn online: app.mobius.academy/math/units/picture_numbers_addition_intro/

1

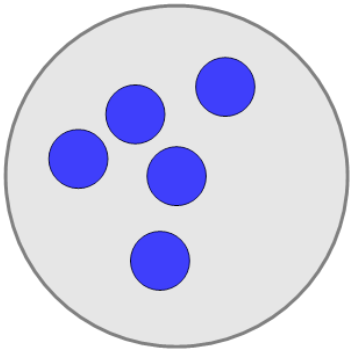

How many circles are shown?

a eight	**b** seven	**c** five
d nine	**e** three	

2

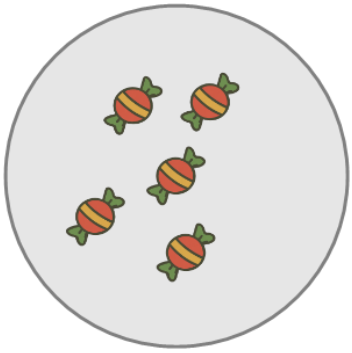

How many candies are shown?

a eight	**b** two	**c** zero
d nine	**e** five	**f** one

3

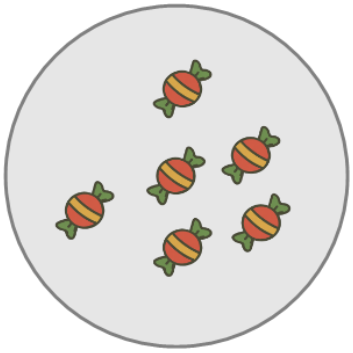

How many candies are shown?

a six	**b** eight	**c** four
d two	**e** ten	**f** one

4

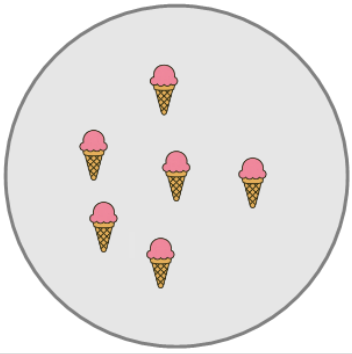

How many ice creams are shown?

a six	**b** four	**c** two
d nine	**e** one	**f** eight

5

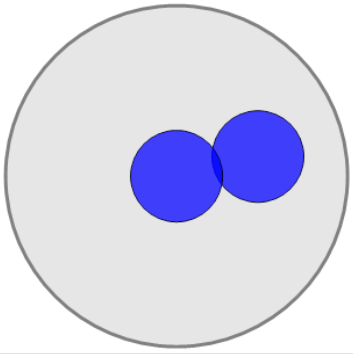

How many circles are shown?

a four	**b** five	**c** two

6

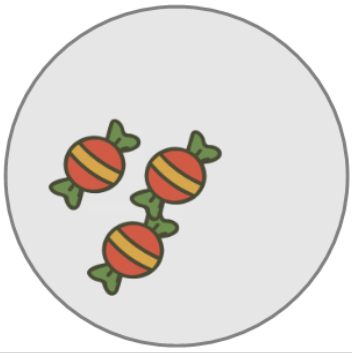

How many candies are shown?

a five	**b** seven	**c** three

7

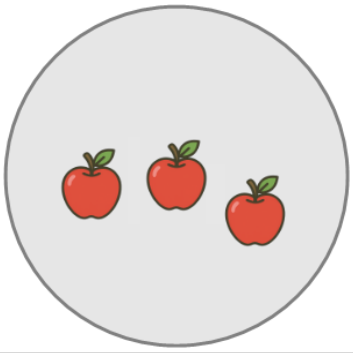

How many apples are shown?

a six	**b** zero	**c** three
d five		