mobius

Math worksheet on *'Picture Numbers - Counting - Picture (Random) to Word (Level 2)'*. Part of a broader unit on *'Picture Numbers - Addition and Subtraction'*

Learn online:

app.mobius.academy/math/units/picture_numbers_addition_subtraction_practice/

1

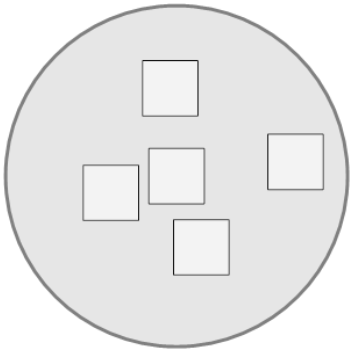

How many white squares are shown?

a five	**b** zero	**c** seven
d two	**e** eight	

2

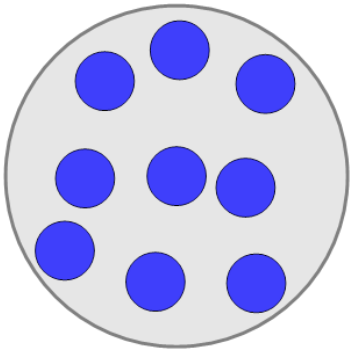

How many blue circles are shown?

a four	**b** twelve
c nine	**d** thirteen
e five	

3

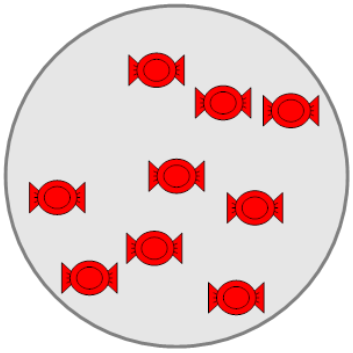

How many red candies are shown?

a twelve	**b** four
c five	**d** nine

4

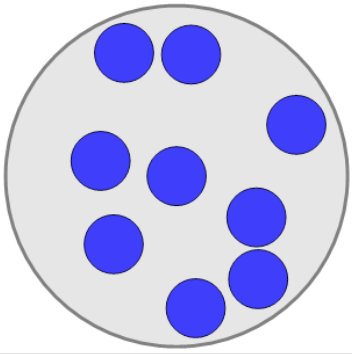

How many blue circles are shown?

a thirteen	**b** five
c four	**d** nine

5

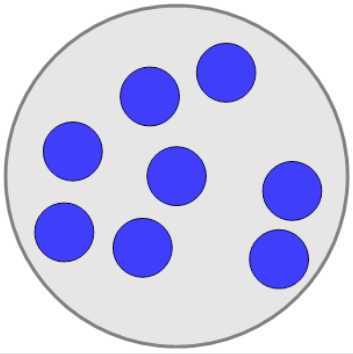

How many blue circles are shown?

a eleven	**b** ten
c five	**d** eight
e twelve	

6

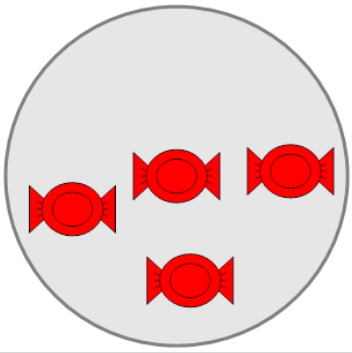

How many red candies are shown?

a zero	**b** eight	**c** four
d one	**e** seven	

7

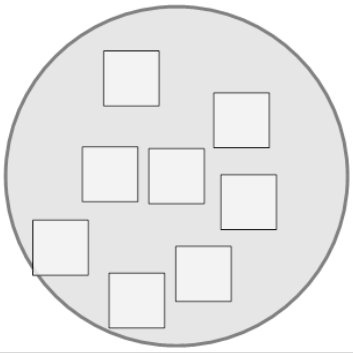

How many white squares are shown?

a eleven	**b** six
c twelve	**d** four
e eight	**f** five

©Mobius Math Club