mobius

Math worksheet on *'Picture Numbers - Counting - Picture to Number (Level 2)'*. Part of a broader unit on *'Picture Numbers - Addition Intro'*

Learn online: app.mobius.academy/math/units/picture_numbers_addition_intro/

1

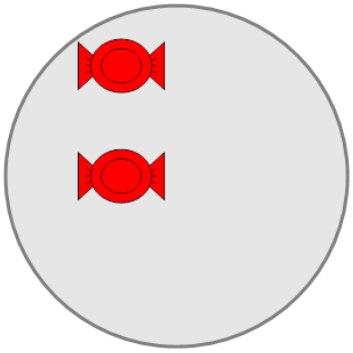

How many red candies are shown?

a	b	c
5	4	2
d		
6		

2

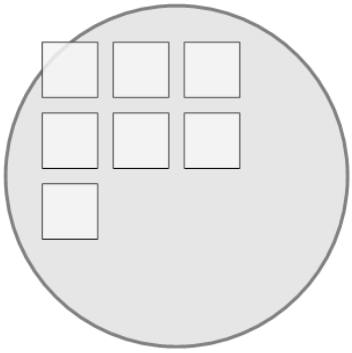

How many white squares are shown?

a	b	c
10	11	5
d	**e**	
7	4	

3

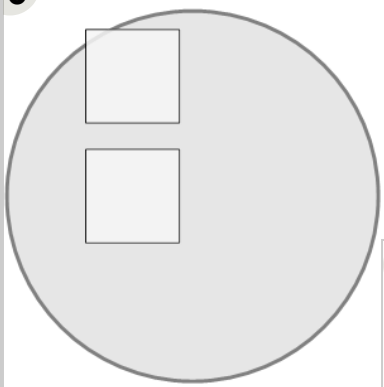

How many white squares are shown?

a	b
2	4

4

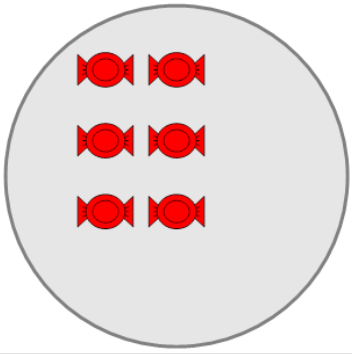

How many red candies are shown?

a	b	c
2	3	9
d		
6		

5

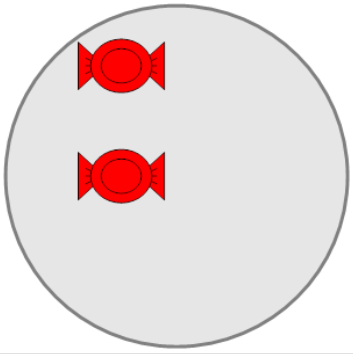

How many red candies are shown?

a	b	c
4	2	0

6

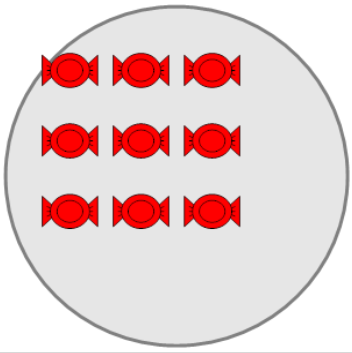

How many red candies are shown?

a	b	c
6	13	4
d	**e**	
5	9	

7

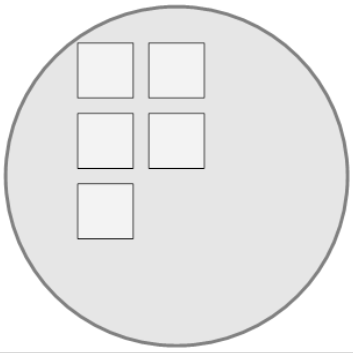

How many white squares are shown?

a	b	c
5	7	3
d	**e**	
8	0	

©Mobius Math Club