Math worksheet on *'Picture Numbers - Counting - Picture to Word (Level 3)'*. Part of a broader unit on *'Picture Numbers - Addition and Subtraction'*

Learn online:

app.mobius.academy/math/units/picture_numbers_addition_subtraction_practice/

1

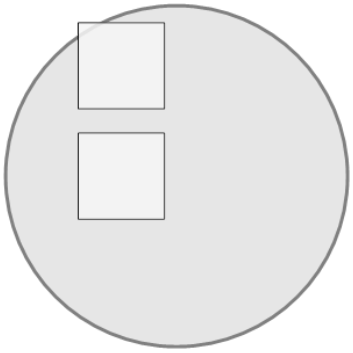

How many white squares are shown?

a six	**b** two	**c** zero

2

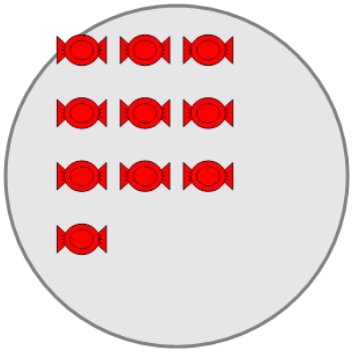

How many red candies are shown?

a seven	**b** six	
c twelve	**d** five	
e ten		

3

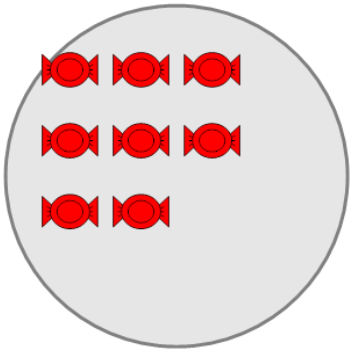

How many red candies are shown?

a eleven	**b** eight	
c five	**d** twelve	
e three		

4

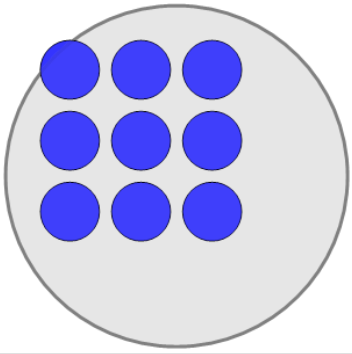

How many blue circles are shown?

a six	**b** twelve	
c four	**d** nine	
e thirteen	**f** seven	

5

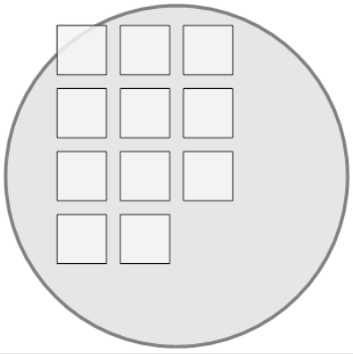

How many white squares are shown?

a six	**b** thirteen	
c seven	**d** eleven	

6

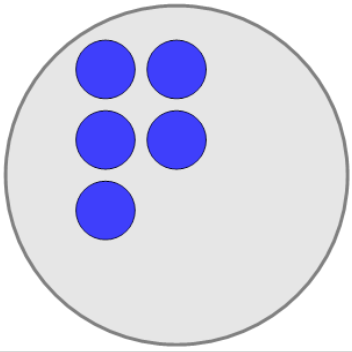

How many blue circles are shown?

a one	**b** eight	**c** two
d seven	**e** five	

7

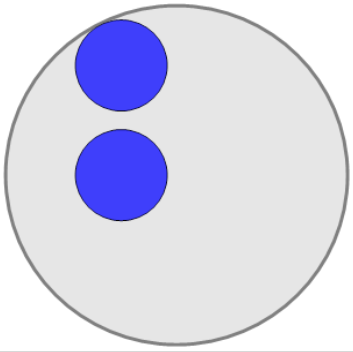

How many blue circles are shown?

a six	**b** two	**c** five
d zero		

©Mobius Math Club