Mobius Math Academy Name:_____

Math worksheet on *'Picture Numbers - Subtracting - Picture to Number (Level 1)'*. Part of a broader unit on *'Picture Numbers - Subtraction Intro'*

Learn online: app.mobius.academy/math/units/picture_numbers_subtraction_intro/

1

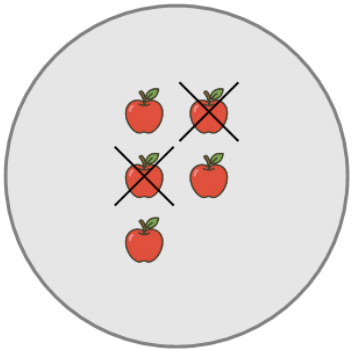

How many orange apples are left?

a 1	**b** 0	**c** 5
d 6	**e** 3	

2

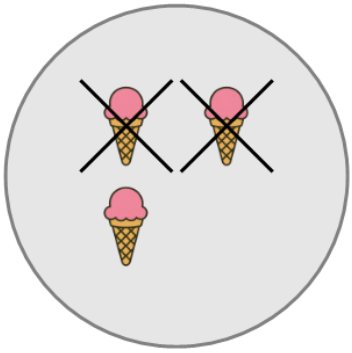

How many orange ice creams are left?

a 4	**b** 1	**c** 3
d 5		

3

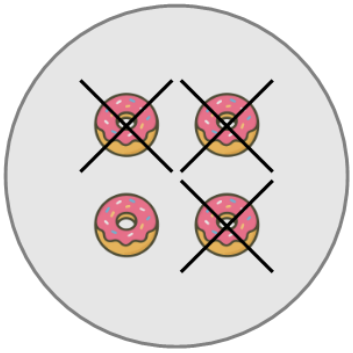

How many orange donuts are left?

a 4	**b** 1	**c** 3

4

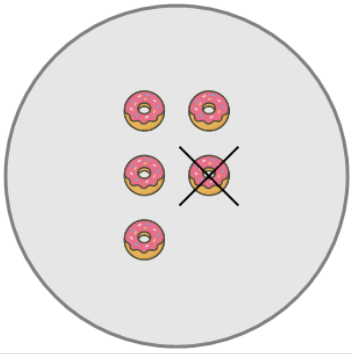

How many orange donuts are left?

a 6	**b** 0	**c** 7
d 4	**e** 2	**f** 1

5

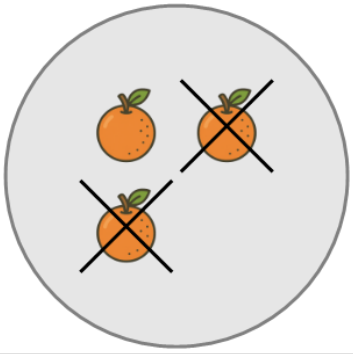

How many orange oranges are left?

a 3	**b** 1	**c** 4

6

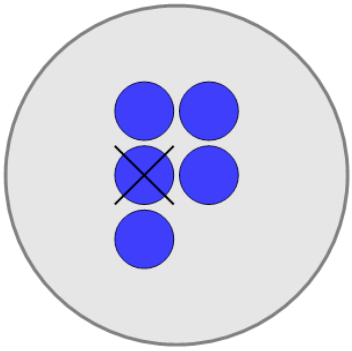

How many blue circles are left?

a 4	**b** 2	**c** 7
d 6	**e** 1	

7

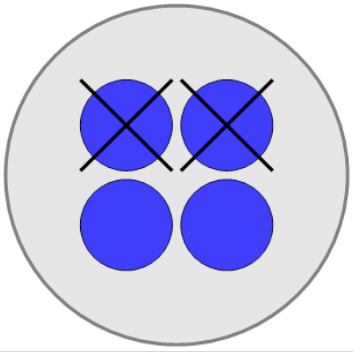

How many blue circles are left?

a 0	**b** 2	**c** 6

©Mobius Academy