Math worksheet on *'Picture Numbers - Subtracting - Picture to Number (Level 2)'*. Part of a broader unit on *'Picture Numbers - Subtraction Intro'*

Learn online: app.mobius.academy/math/units/picture_numbers_subtraction_intro/

**1**

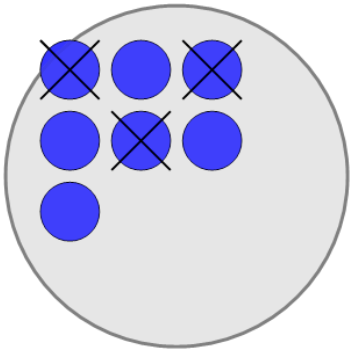

How many blue circles are left?

| a | b | c |
|---|---|---|
| 7 | 0 | 4 |
| **d** | **e** | **f** |
| 6 | 2 | 8 |

**2**

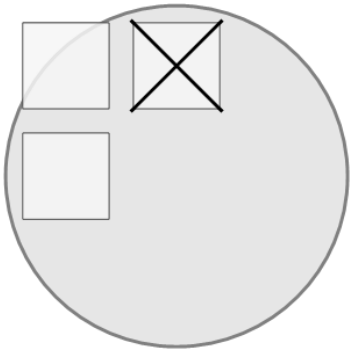

How many white squares are left?

| a | b | c |
|---|---|---|
| 4 | 6 | 2 |

**3**

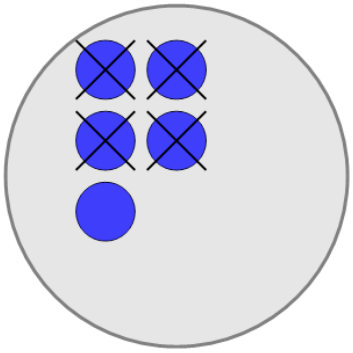

How many blue circles are left?

| a | b | c |
|---|---|---|
| 4 | 5 | 1 |
| **d** | | |
| 3 | | |

**4**

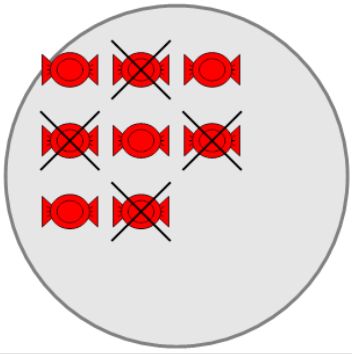

How many red candies are left?

| a | b | c |
|---|---|---|
| 7 | 8 | 1 |
| **d** | **e** | **f** |
| 4 | 2 | 0 |

**5**

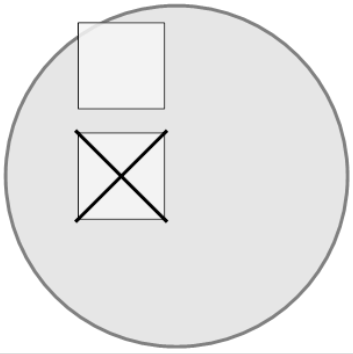

How many white squares are left?

| a | b | c |
|---|---|---|
| 1 | 3 | 4 |
| **d** | | |
| 5 | | |

**6**

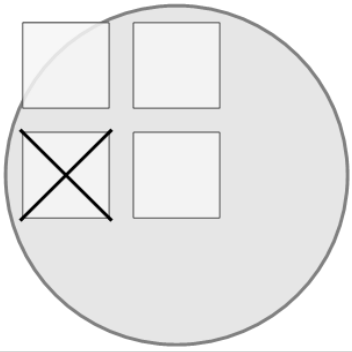

How many white squares are left?

| a | b | c |
|---|---|---|
| 0 | 6 | 5 |
| **d** | **e** | **f** |
| 3 | 7 | 1 |

**7**

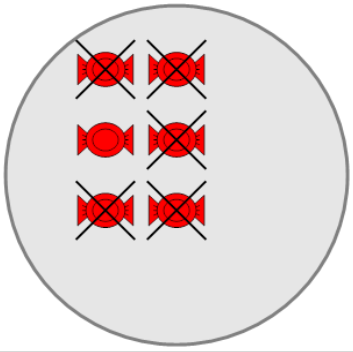

How many red candies are left?

| a | b | c |
|---|---|---|
| 3 | 1 | 4 |

©Mobius Math Club