Mobius Math Club Name:_____

Math worksheet on *'Picture Numbers - Subtracting - Picture to Number (Level 3)'*. Part of a broader unit on *'Picture Numbers - Addition and Subtraction'*

Learn online:

app.mobius.academy/math/units/picture_numbers_addition_subtraction_practice/

1

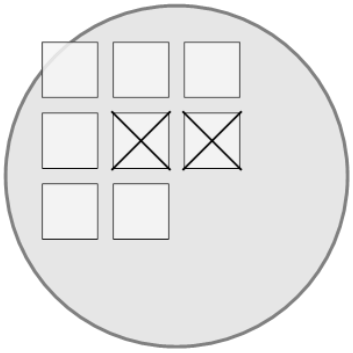

How many white squares are left?

a	b	c
3	9	6
d	**e**	**f**
4	2	10

2

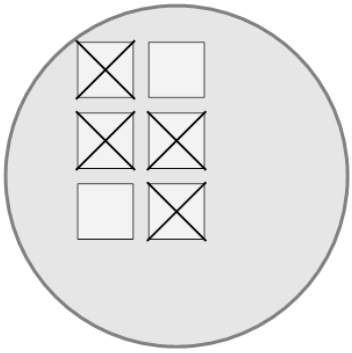

How many white squares are left?

a	b	c
0	6	4
d	**e**	
2	5	

3

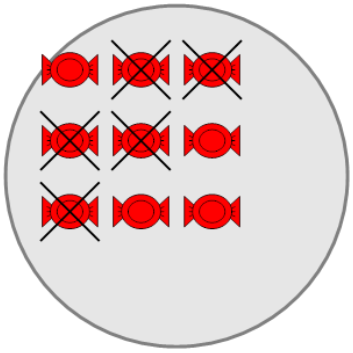

How many red candies are left?

a	b	c
1	8	6
d	**e**	**f**
0	4	7

4

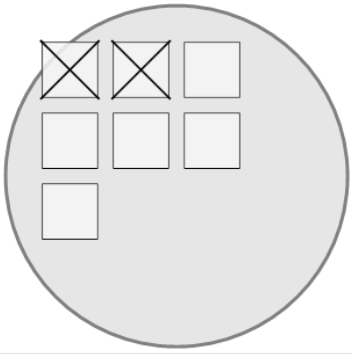

How many white squares are left?

a	b	c
9	3	0
d	**e**	**f**
8	2	5

5

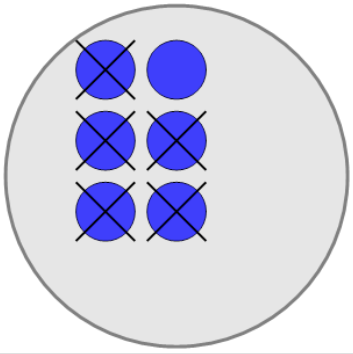

How many blue circles are left?

a	b	c
1	4	3

6

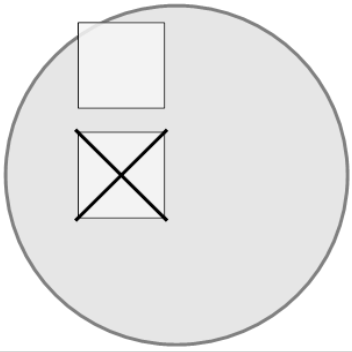

How many white squares are left?

a	b	c
1	3	5
d		
4		

7

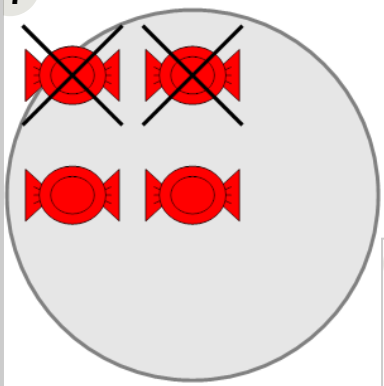

How many red candies are left?

a	b
5	2

©Mobius Math Club