Mobius Math Academy Name:_____

Math worksheet on *'Picture Numbers - Subtracting - Picture to Word (Level 1)'*. Part of a broader unit on *'Picture Numbers - Subtraction Intro'*

Learn online: app.mobius.academy/math/units/picture_numbers_subtraction_intro/

1

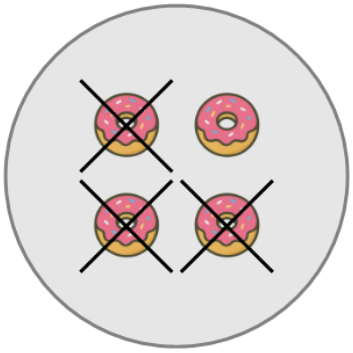

How many orange donuts are left?

a three
b one
c five
d four

2

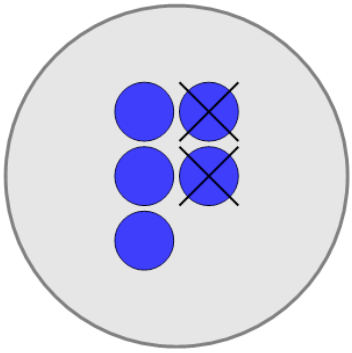

How many blue circles are left?

a one
b five
c three
d six
e seven
f zero

3

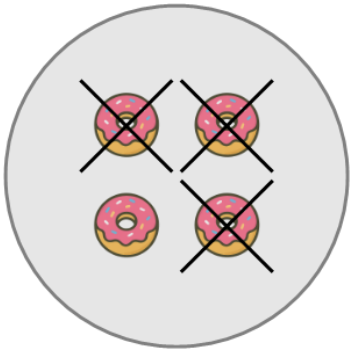

How many orange donuts are left?

a one
b three
c four

4

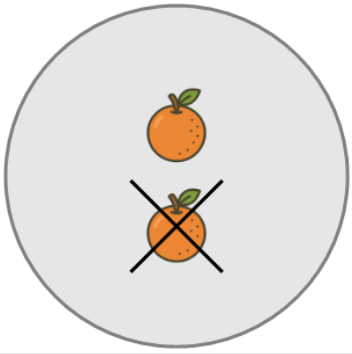

How many orange oranges are left?

a three
b one
c four

5

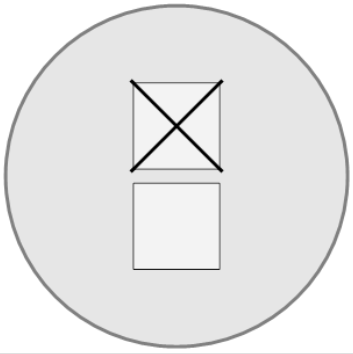

How many white squares are left?

a four
b three
c one
d five

6

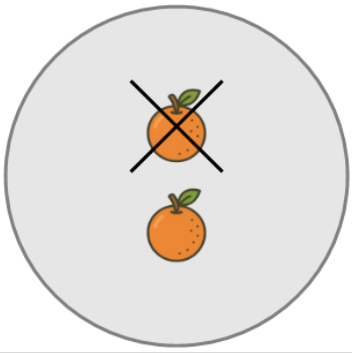

How many orange oranges are left?

a one
b three
c four

7

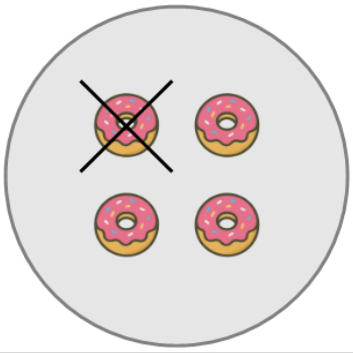

How many orange donuts are left?

a five
b zero
c three
d six
e one

©Mobius Academy