mobius

Math worksheet on *'Ratios - Calculate Value from Total and Item Ratio (Level 1)'*. Part of a broader unit on *'Rates and Ratios - Advanced'*

Learn online: app.mobius.academy/math/units/rates_and_ratios_advanced/

1

How many dogs are there?

ALL pets : 7

(cats:dogs) = (5:2)

a	b	c	d
8	1	7	2

2

How many soccer balls are there?

ALL balls : 7

(tennis:soccer) = (5:2)

a	b	c	d
9	5	2	3

3

How many cats are there?

ALL pets : 7

(cats:dogs) = (2:5)

a	b	c	d
11	2	8	1

4

How many soccer balls are there?

ALL balls : 8

(tennis:soccer) = (5:3)

a	b	c	d
3	2	7	9

5

How many girls are there?

ALL kids : 7

(boys:girls) = (5:2)

a	b	c	d
7	9	2	8

6

How many dogs are there?

ALL pets : 9

(cats:dogs) = (5:4)

a	b	c	d
6	7	1	4

7

How many boys are there?

ALL kids : 5

(boys:girls) = (2:3)

a	b	c	d
5	7	4	2

©Mobius Math Club