Math worksheet on *'2D Shapes by Side Count (Level 1)'*. Part of a broader unit on *'Geometry Basics - Intro'*

Learn online: app.mobius.academy/math/units/geometry_basics/

1

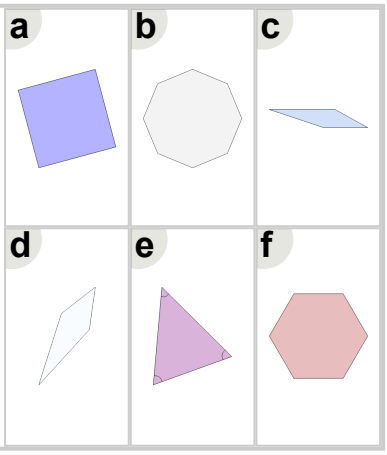

Select the shape that is described

8 sides

2

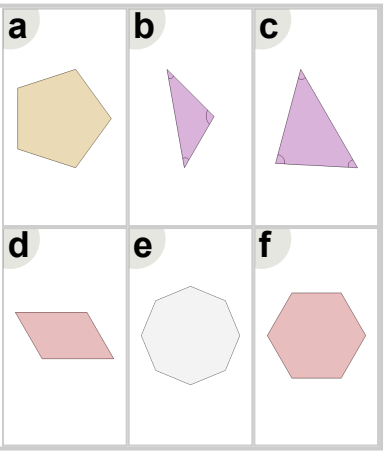

Select the shape that is described

4 sides

3

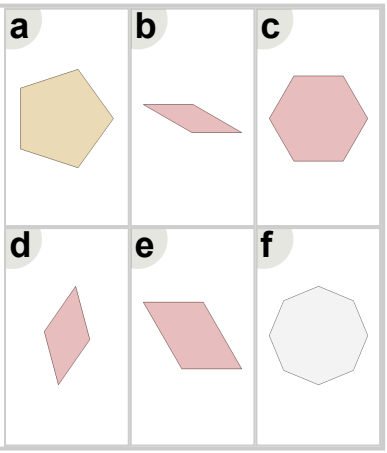

Select the shape that is described

5 sides

4

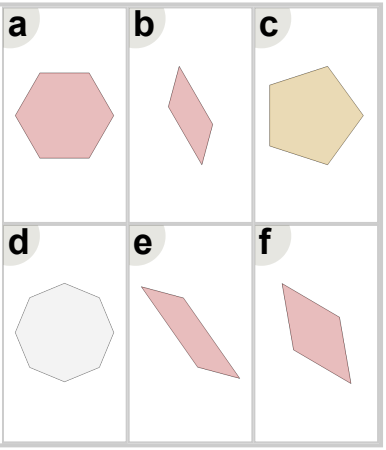

Select the shape that is described

6 sides

5

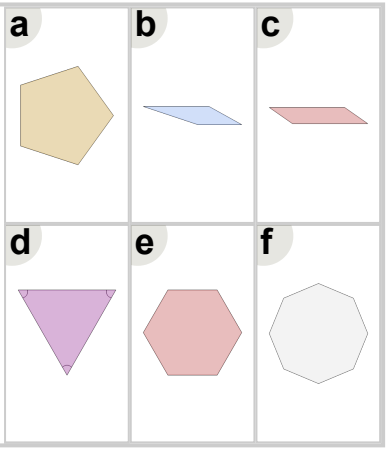

Select the shape that is described

3 sides

©Mobius Math Club