Math worksheet on *'2D Shapes - Side and Vertex Naming - Image to Name (Level 1)'*. Part of a broader unit on *'Geometry - Shape Classification (2D) - Intro'*

Learn online:

app.mobius.academy/math/units/geometry_shapes_2d_classifying_intro/

1

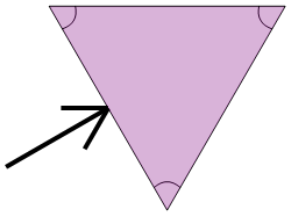

What is the arrow pointing to on this shape?

a face	**b** side
c vertex	

2

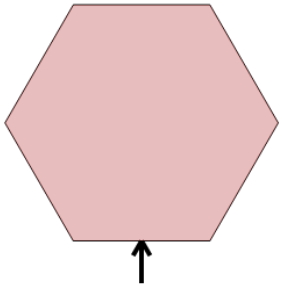

What is the arrow pointing to on this shape?

a vertex	**b** face
c side	

3

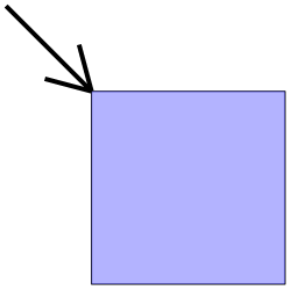

What is the arrow pointing to on this shape?

a side	**b** vertex
c face	

4

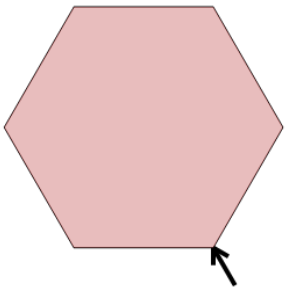

What is the arrow pointing to on this shape?

a face	**b** vertex
c side	

5

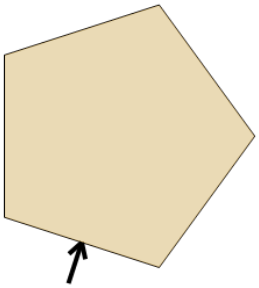

What is the arrow pointing to on this shape?

a vertex	**b** face
c side	

6

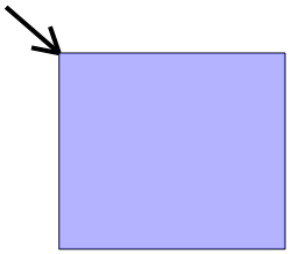

What is the arrow pointing to on this shape?

a side	**b** face
c vertex	

7

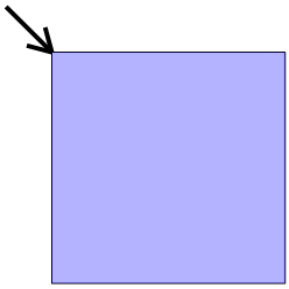

What is the arrow pointing to on this shape?

a vertex	**b** face
c side	