Math worksheet on *'2D Shape Congruent or Similar - Image and Property to Image (Level 1)'*. Part of a broader unit on *'Geometry Basics - Practice'*

Learn online: app.mobius.academy/math/units/geometry_basics_practice/

1

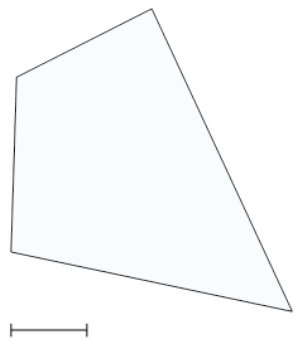

Which image is similar to this shape?

a

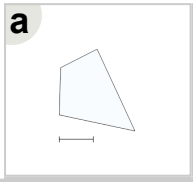

b

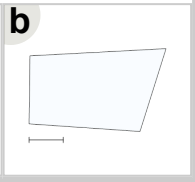

2

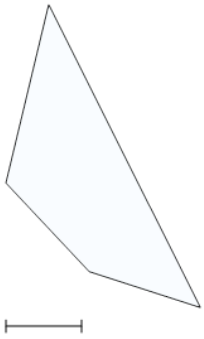

Which image is neither similar nor congruent to this shape?

a

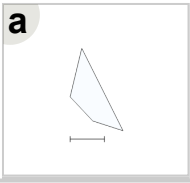

b

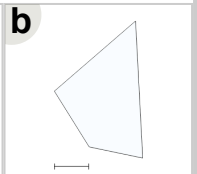

3

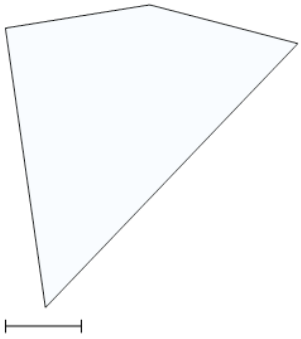

Which image is neither similar nor congruent to this shape?

a

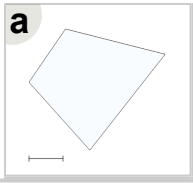

b

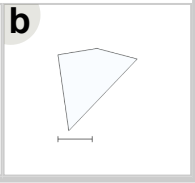

4

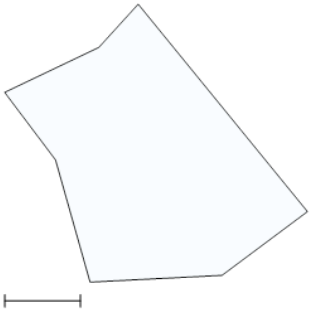

Which image is similar to this shape?

a

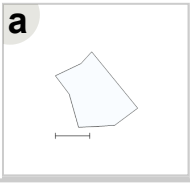

b

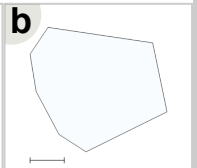

5

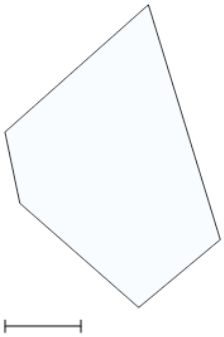

Which image is congruent to this shape?

a

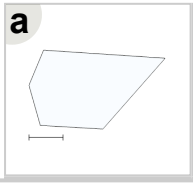

b

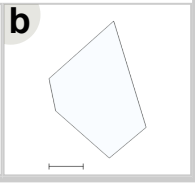

6

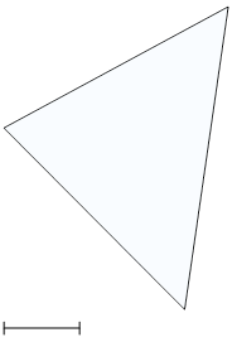

Which image is neither similar nor congruent to this shape?

a

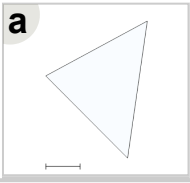

b

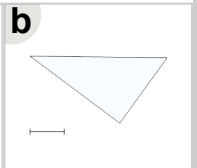

7

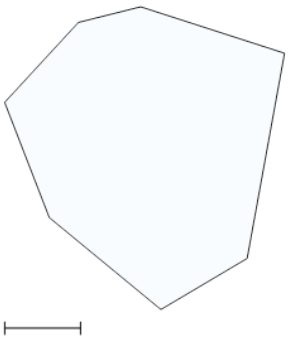

Which image is similar to this shape?

a

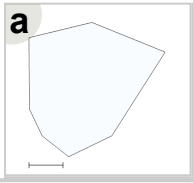

b

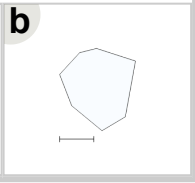