Math worksheet on *'2D Shape Congruent or Similar - Image and Property to Image (Level 2)'*. Part of a broader unit on *'Geometry Basics - Advanced'*

Learn online: app.mobius.academy/math/units/geometry_basics_advanced/

**1**

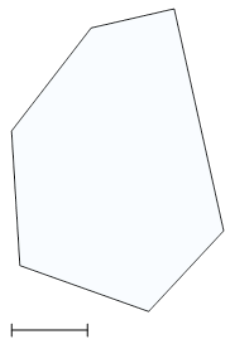

Which image is similar to this shape?

**a**

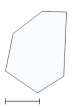

**b**

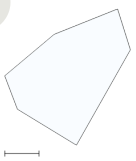

**2**

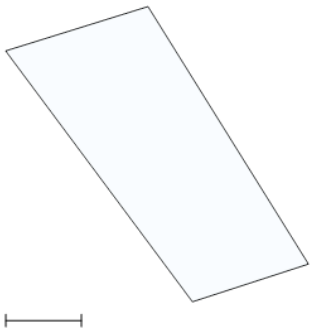

Which image is neither similar nor congruent to this shape?

**a**

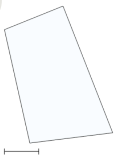

**b**

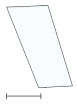

**3**

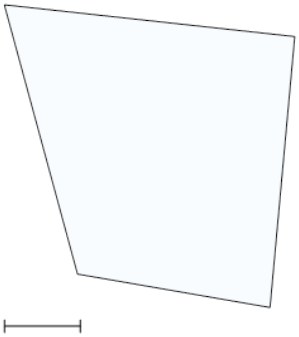

Which image is neither similar nor congruent to this shape?

**a**

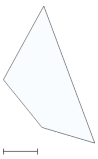

**b**

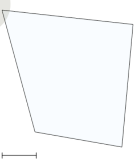

**4**

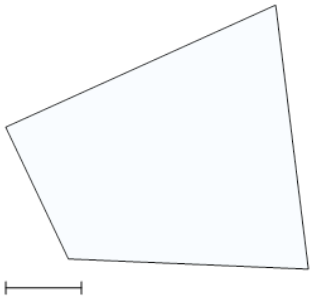

Which image is neither similar nor congruent to this shape?

**a**

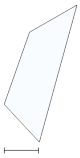

**b**

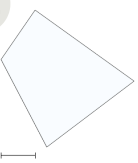

**5**

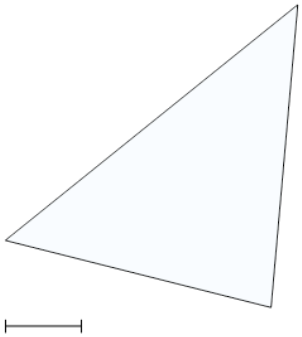

Which image is congruent to this shape?

**a**

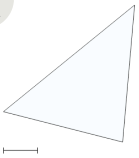

**b**

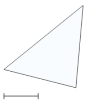

**6**

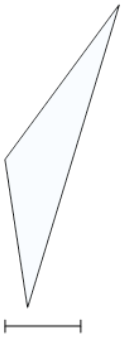

Which image is similar to this shape?

**a**

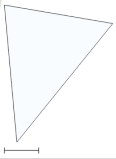

**b**

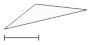

**7**

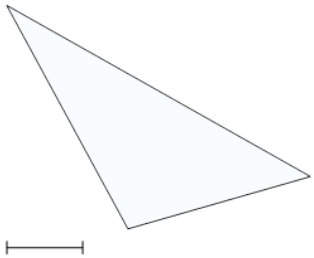

Which image is similar to this shape?

**a**

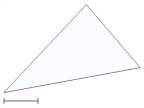

**b**

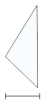