Mobius Math Academy Name:_____

Math worksheet on *'3D Shapes - Count Edges (Level 1)'*. Part of a broader unit on *'Geometry Basics - Advanced'*

Learn online: app.mobius.academy/math/units/geometry_basics_advanced/

1

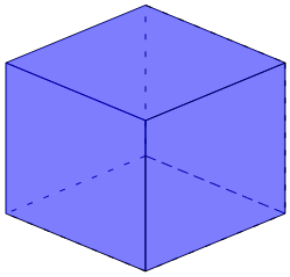

Count how many edges this shape has

a	b	c
11	10	12
d		
13		

2

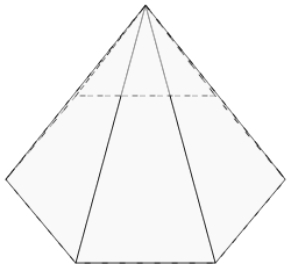

Count how many edges this shape has

a	b	c
12	13	10
d		
11		

3

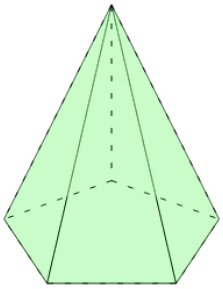

Count how many edges this shape has

a	b	c
10	9	11
d		
8		

4

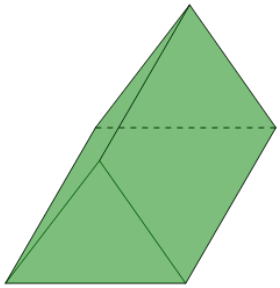

Count how many edges this shape has

a	b	c
7	8	9
d		
10		

5

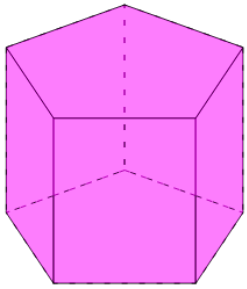

Count how many edges this shape has

a	b	c
15	16	13
d		
14		

6

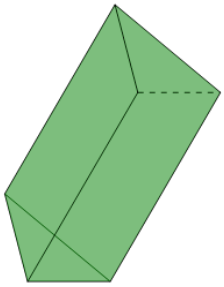

Count how many edges this shape has

a	b	c
7	9	10
d		
8		

7

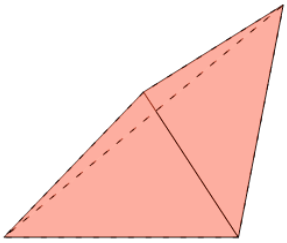

Count how many edges this shape has

a	b	c
6	4	7
d		
5		