Mobius Math Academy Name:_____

Math worksheet on *'3D Shapes - Count Vertices (Level 1)'*. Part of a broader unit on *'Geometry Basics - Advanced'*

Learn online: app.mobius.academy/math/units/geometry_basics_advanced/

1

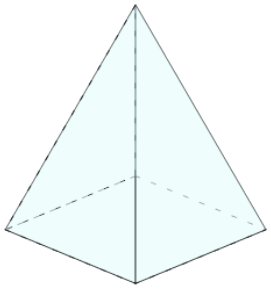

Count how many vertices this shape has

a	b	c
6	5	4
d		
3		

2

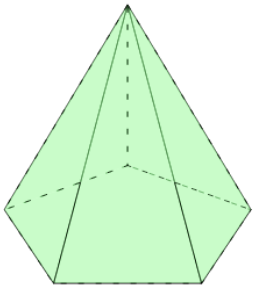

Count how many vertices this shape has

a	b	c
6	7	4
d		
5		

3

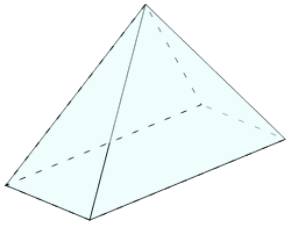

Count how many vertices this shape has

a	b	c
6	3	5
d		
4		

4

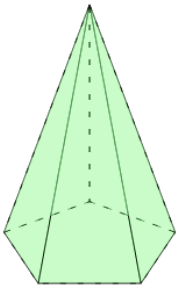

Count how many vertices this shape has

a	b	c
6	4	5
d		
7		

5

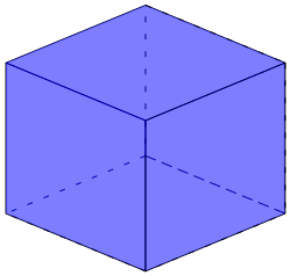

Count how many vertices this shape has

a	b	c
6	7	9
d		
8		

6

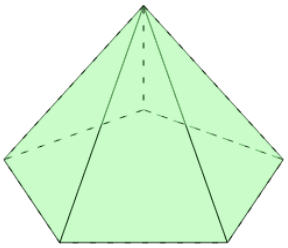

Count how many vertices this shape has

a	b	c
7	5	4
d		
6		

7

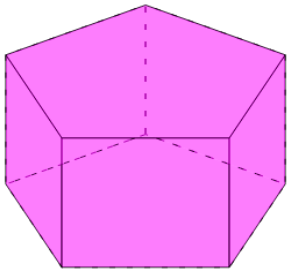

Count how many vertices this shape has

a	b	c
11	8	9
d		
10		

©Mobius Academy Math learning portal. Enrichment classes. Tutoring. Math games to engage kids. (mobius.academy)