Math worksheet on *'3D Shapes - Is the Shape a Prism or Pyramid (Level 1)'*. Part of a broader unit on *'Geometry - Shape Classification (3D) - Intro'*

Learn online:

app.mobius.academy/math/units/geometry_shapes_3d_classifying_intro/

1

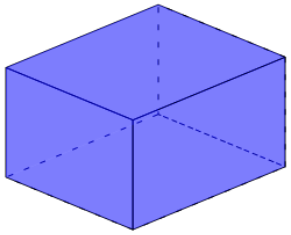

Is the shape a prism, pyramid, or neither

a prism	**b** pyramid
c neither	

2

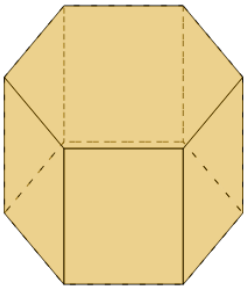

Is the shape a prism, pyramid, or neither

a prism	**b** pyramid
c neither	

3

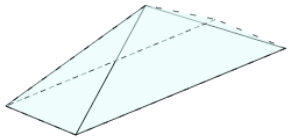

Is the shape a prism, pyramid, or neither

a prism	**b** pyramid
c neither	

4

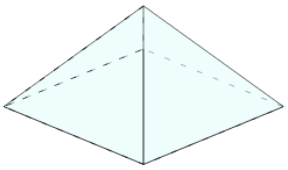

Is the shape a prism, pyramid, or neither

a prism	**b** pyramid
c neither	

5

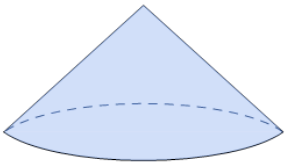

Is the shape a prism, pyramid, or neither

a prism	**b** pyramid
c neither	

6

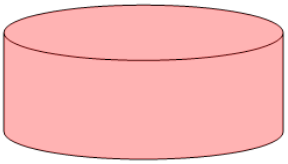

Is the shape a prism, pyramid, or neither

a prism	**b** pyramid
c neither	

7

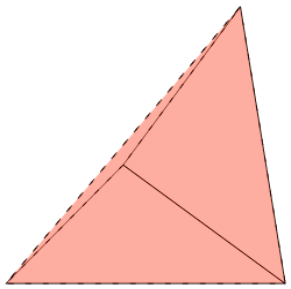

Is the shape a prism, pyramid, or neither

a prism	**b** pyramid
c neither	

©Mobius Math Club