Math worksheet on *'Nets of 3D Shapes - Net Is Specific Type (Yes/No) (Level 1)'*. Part of a broader unit on *'Geometry - Shape Classification (3D) - Intro'*

Learn online:

app.mobius.academy/math/units/geometry_shapes_3d_classifying_intro/

1

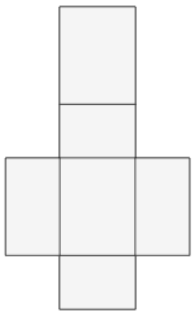

Does this net represent a Sphere?

a Yes

b No

2

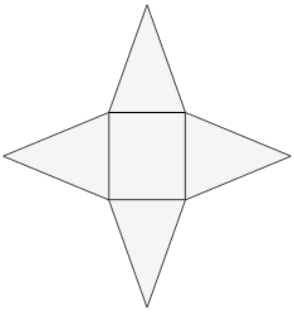

Does this net represent a Rectangular Pyramid?

a Yes

b No

3

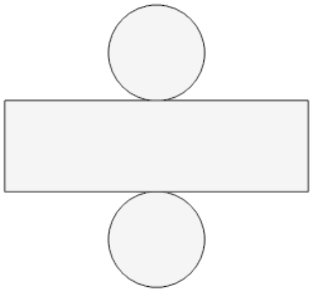

Does this net represent a Cylinder?

a Yes

b No

4

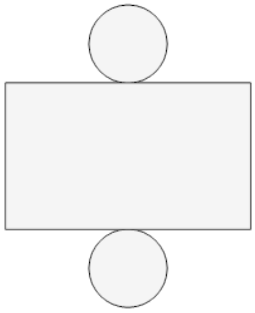

Does this net represent a Square Pyramid?

a Yes

b No

5

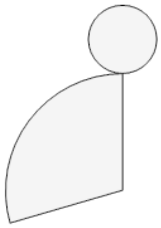

Does this net represent a Triangular Prism?

a Yes

b No

6

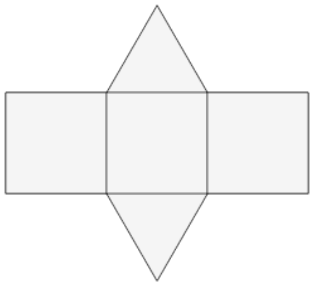

Does this net represent a Rectangular Pyramid?

a Yes

b No

7

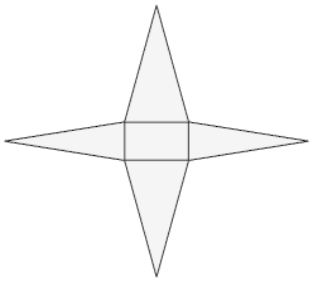

Does this net represent a Rectangular Pyramid?

a Yes

b No

©Mobius Math Club