Mobius Math Club Name:_____

Math worksheet on *'Nets of 3D Shapes - Shape Image to Net (Level 1)'*. Part of a broader unit on *'Geometry - Surface Area of 3D Shapes - Intro'*

Learn online:

app.mobius.academy/math/units/geometry_surface_area_basic_shapes_intro/

1

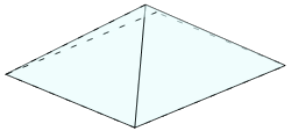

What net would make this 3D shape?

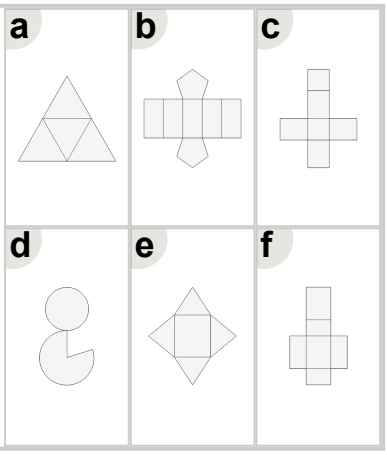

2

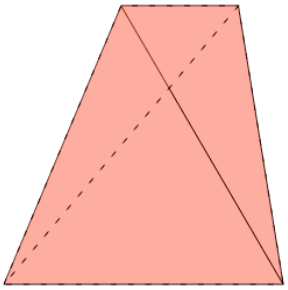

What net would make this 3D shape?

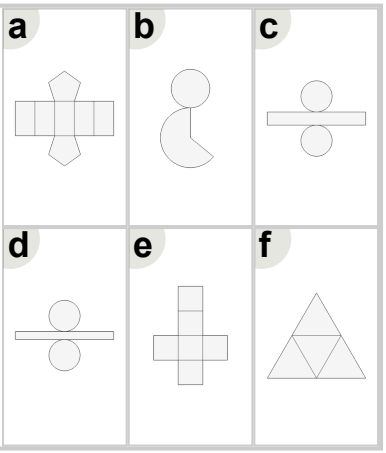

3

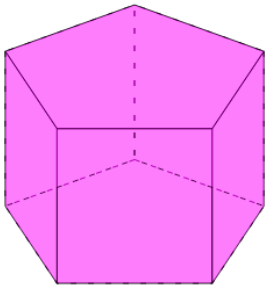

What net would make this 3D shape?

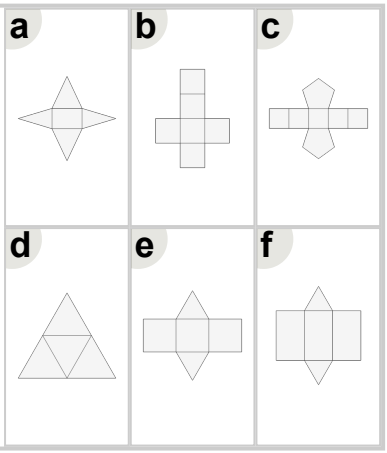

4

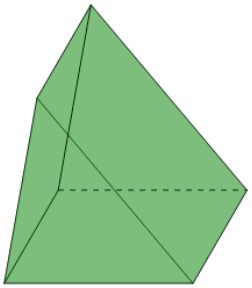

What net would make this 3D shape?

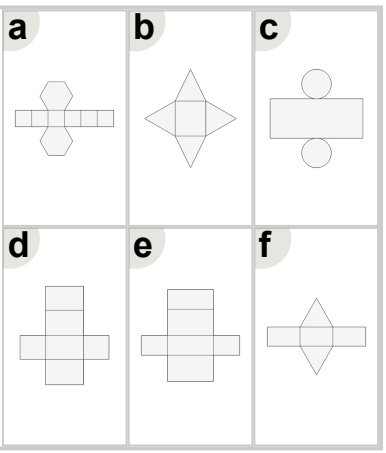

5

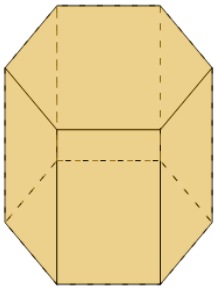

What net would make this 3D shape?

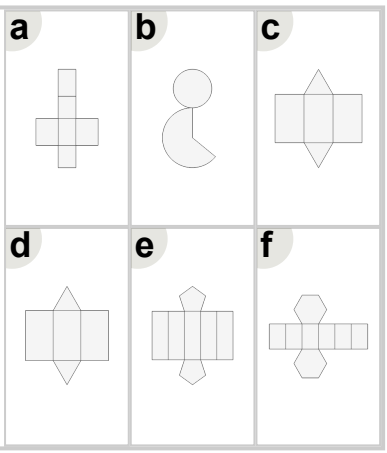

6

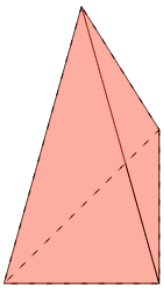

What net would make this 3D shape?

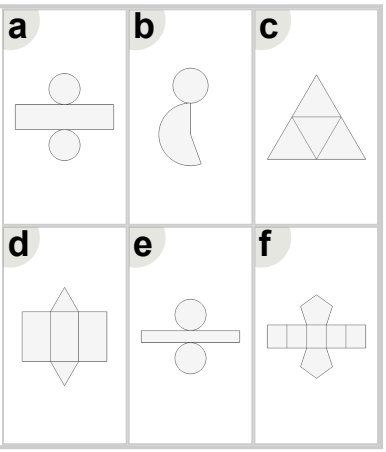

7

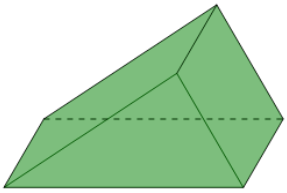

What net would make this 3D shape?

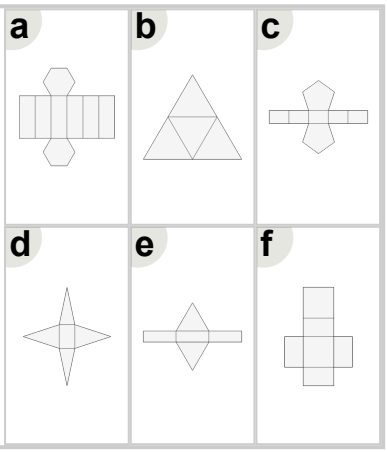

©Mobius Math Club