Math worksheet on *'3D Shapes - Side, Vertex, Face Naming - Name to Image (Level 2)'*. Part of a broader unit on *'Geometry Basics - Advanced'*

Learn online: app.mobius.academy/math/units/geometry_basics_advanced/

1 Which arrow is pointing to a face of the Tetrahedron?

Tetrahedron: face

a

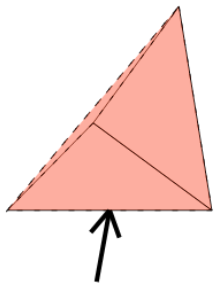

b

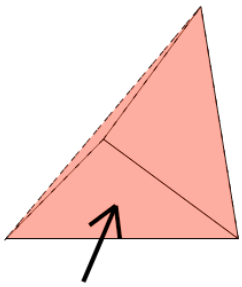

2 Which arrow is pointing to a vertex of the Pentagonal Prism?

Pentagonal Prism: vertex

a

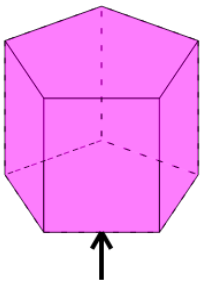

b

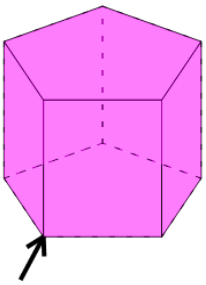

3 Which arrow is pointing to a face of the Triangular Prism?

Triangular Prism: face

a

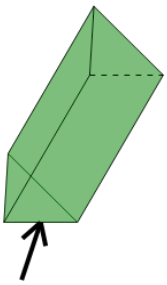

b

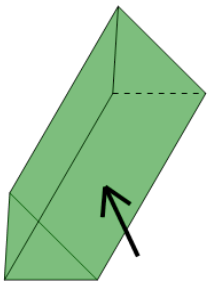

4 Which arrow is pointing to a vertex of the Cube?

Cube: vertex

a

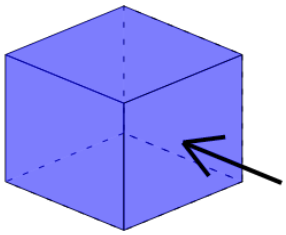

b

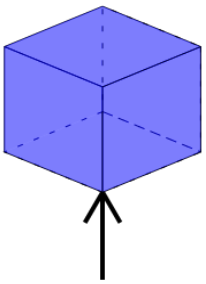

5 Which arrow is pointing to a vertex of the Square Pyramid?

Square Pyramid: vertex

a

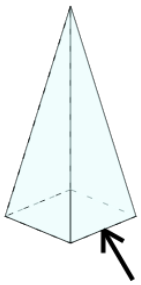

b

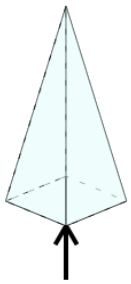

6

Rectangular Pyramid: side

Which arrow is pointing to a side of the Rectangular Pyramid?

a

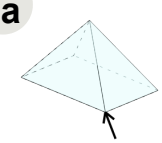

b

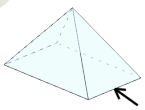

7 Which arrow is pointing to a face of the Hexagonal Pyramid?

Hexagonal Pyramid: face

a

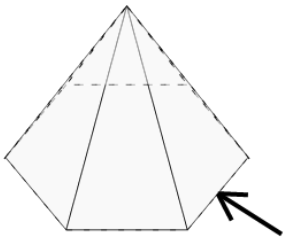

b

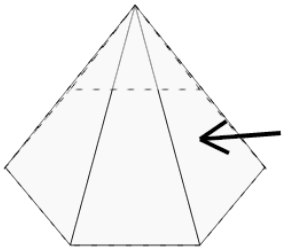