Math worksheet on *'Is Shape a Parallelogram (from image) (Level 2)'*. Part of a broader unit on *'Geometry - Shape Classification (2D) - Intro'*

Learn online:

app.mobius.academy/math/units/geometry_shapes_2d_classifying_intro/

1

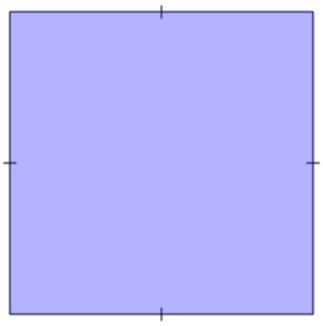

Is the shape a parallelogram

- **a** Not a Parallelogram
- **b** Parallelogram

2

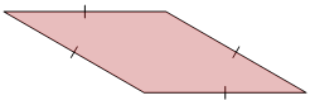

Is the shape a parallelogram

- **a** Not a Parallelogram
- **b** Parallelogram

3

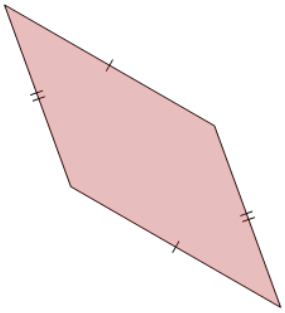

Is the shape a parallelogram

- **a** Not a Parallelogram
- **b** Parallelogram

4

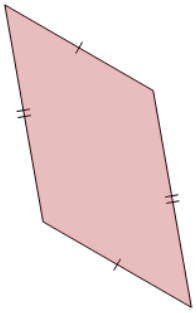

Is the shape a parallelogram

- **a** Not a Parallelogram
- **b** Parallelogram

5

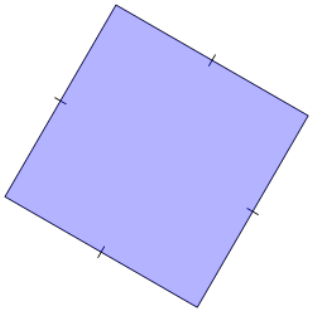

Is the shape a parallelogram

- **a** Not a Parallelogram
- **b** Parallelogram

6

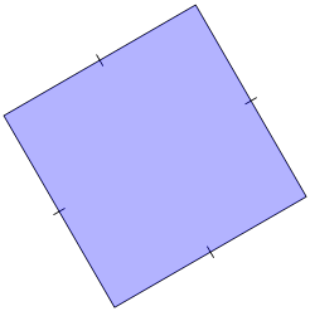

Is the shape a parallelogram

- **a** Not a Parallelogram
- **b** Parallelogram

7

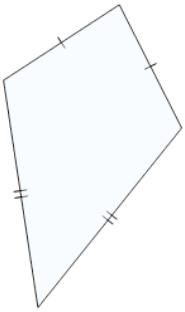

Is the shape a parallelogram

- **a** Parallelogram
- **b** Not a Parallelogram

©Mobius Math Club