Math worksheet on *'Parts of a Circle (Advanced) - True/False (Level 2)'*. Part of a broader unit on *'Geometry - Intermediate - Intro'*

Learn online: app.mobius.academy/math/units/geometry_intermediate_intro/

1

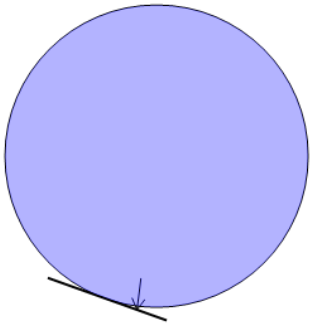

Is the part of the circle identified by the arrow a 'sector'?

a It is a sector

b It is not a sector

2

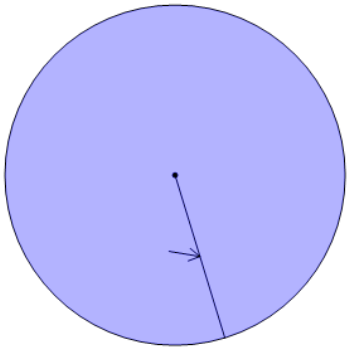

Is the part of the circle identified by the arrow a 'radius'?

a It is a radius

b It is not a radius

3

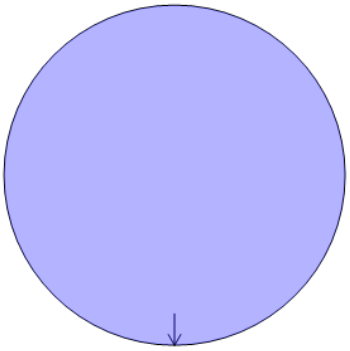

Is the part of the circle identified by the arrow a 'radius'?

a It is a radius

b It is not a radius

4

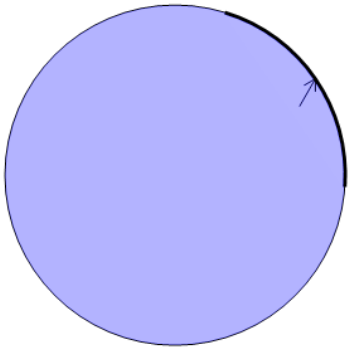

Is the part of the circle identified by the arrow a 'segment'?

a It is a segment

b It is not a segment

5

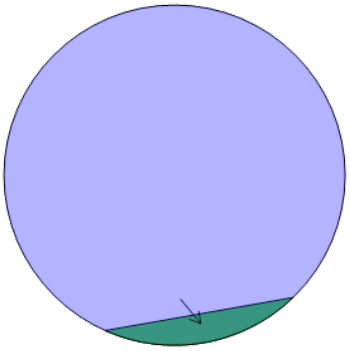

Is the part of the circle identified by the arrow a 'radius'?

a It is a radius

b It is not a radius

6

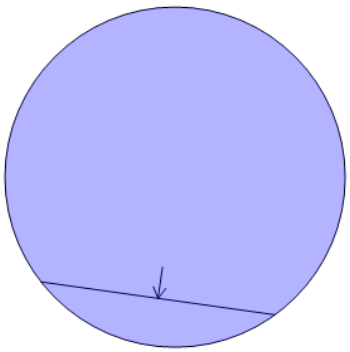

Is the part of the circle identified by the arrow a 'center'?

a It is a center

b It is not a center

7

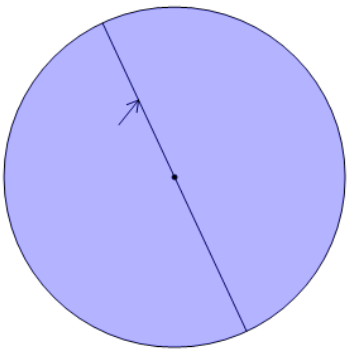

Is the part of the circle identified by the arrow an 'arc'?

a It is an arc

b It is not an arc