Math worksheet on *'Parts of a Circle - First Time (Level 1)'*. Part of a broader unit on *'Geometry Basics - Practice'*

Learn online: app.mobius.academy/math/units/geometry_basics_practice/

1

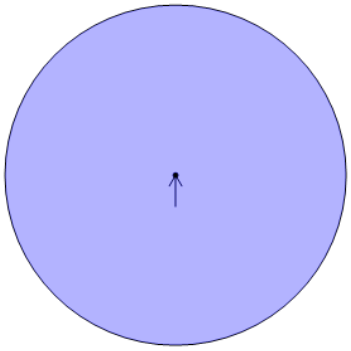

In geometry the position in the middle that is the same distance from all points on the edge is called what?

- **a** center
- **b** certain

2

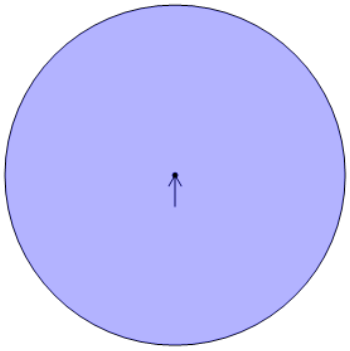

In geometry the position in the middle that is the same distance from all points on the edge is called what?

- **a** center
- **b** cantilevered

3

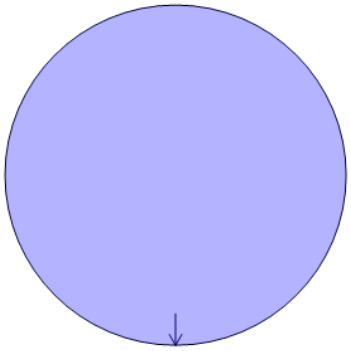

In geometry the outer edge of the circle is called what?

- **a** centrifugal
- **b** circumference

4

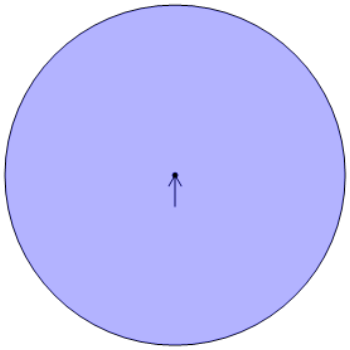

In geometry the position in the middle that is the same distance from all points on the edge is called what?

- **a** carrot
- **b** center

5

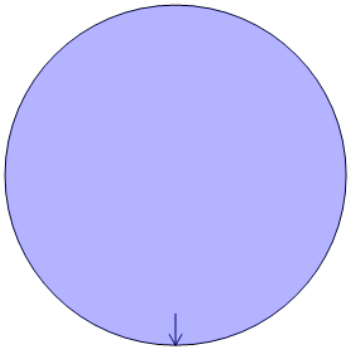

In geometry the outer edge of the circle is called what?

- **a** circumference
- **b** celestial

6

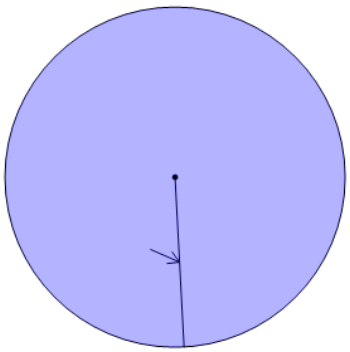

In geometry a line from the center to the edge is called what?

- **a** radius
- **b** rheumatoid

7

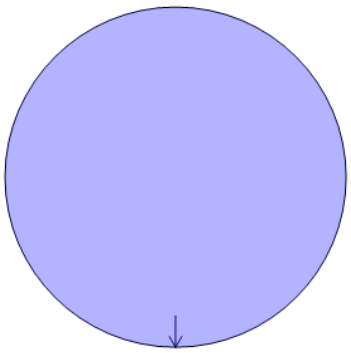

In geometry the outer edge of the circle is called what?

- **a** certain
- **b** circumference