Math worksheet on *'Classifying Polygons by Sides - Reversed (Level 1)'*. Part of a broader unit on *'Geometry Basics - Practice'*

Learn online: app.mobius.academy/math/units/geometry_basics_practice/

1 Select the shape that is named

Hexagon

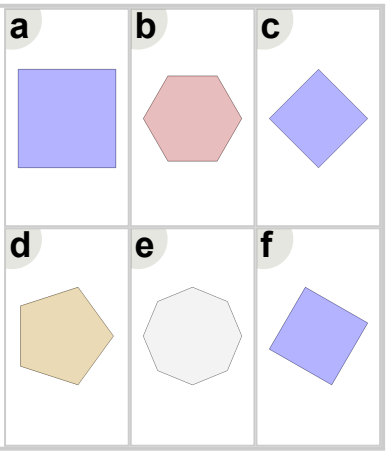

2 Select the shape that is named

Pentagon

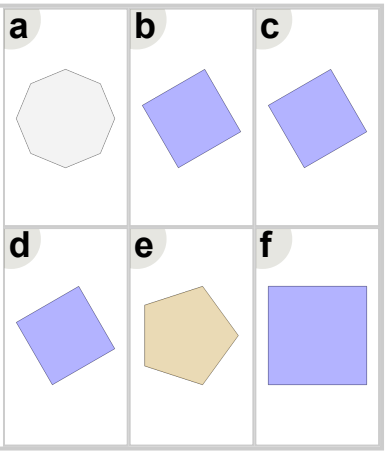

3 Select the shape that is named

Square

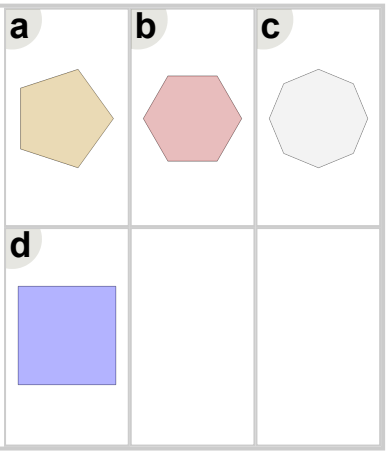

4 Select the shape that is named

Octagon

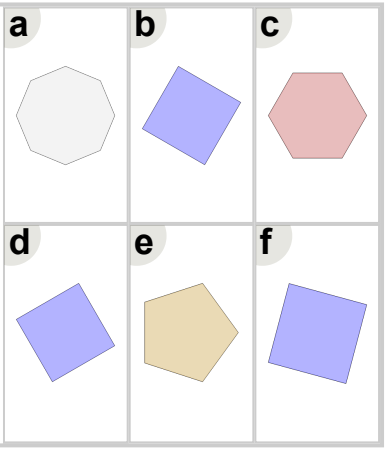