Math worksheet on *'Classifying Polygons by Sides (Level 2)'*. Part of a broader unit on *'Geometry Basics - Practice'*

Learn online: app.mobius.academy/math/units/geometry_basics_practice/

1

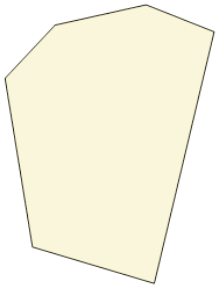

Name the type of shape

- **a** octagon
- **b** quadrilateral
- **c** hexagon
- **d** pentagon

2

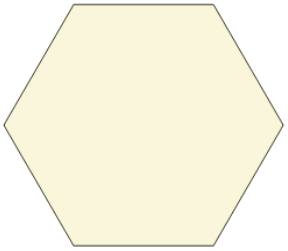

Name the type of shape

- **a** pentagon
- **b** octagon
- **c** quadrilateral
- **d** hexagon

3

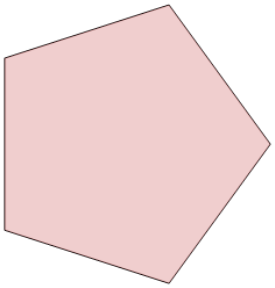

Name the type of shape

- **a** octagon
- **b** hexagon
- **c** pentagon
- **d** quadrilateral

4

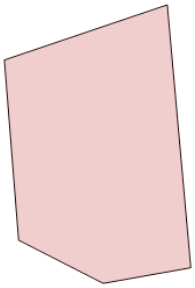

Name the type of shape

- **a** pentagon
- **b** octagon
- **c** hexagon
- **d** quadrilateral

5

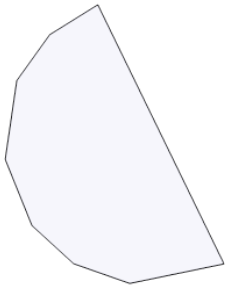

Name the type of shape

- **a** pentagon
- **b** quadrilateral
- **c** octagon
- **d** hexagon

6

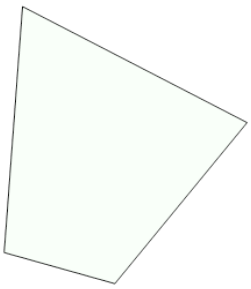

Name the type of shape

- **a** octagon
- **b** hexagon
- **c** pentagon
- **d** quadrilateral

7

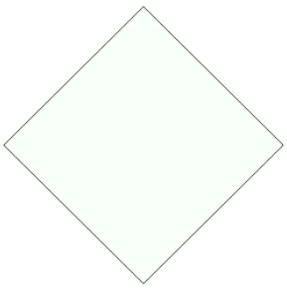

Name the type of shape

- **a** octagon
- **b** quadrilateral
- **c** pentagon
- **d** hexagon