Math worksheet on *'Statistics - Mean - Pictures to Concept (Level 2)'*. Part of a broader unit on *'Probability and Statistics - Mean, Median, and Mode Intro'*

Learn online:

app.mobius.academy/math/units/probability_and_statistics_mean_median_mode_intr

1

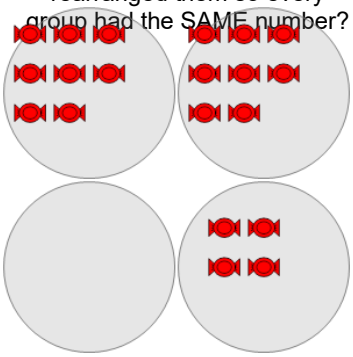

How many red candies would be in each group if you rearranged them so every group had the SAME number?

a	b	c
5	2	4
d	**e**	**f**
3	1	8

2

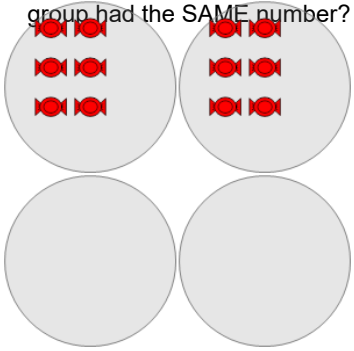

How many red candies would be in each group if you rearranged them so every group had the SAME number?

a	b	c
4	0	5
d	**e**	**f**
2	1	3

3

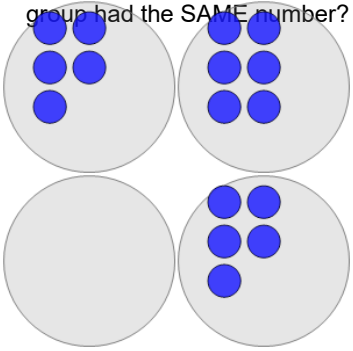

How many blue circles would be in each group if you rearranged them so every group had the SAME number?

a	b	c
7	2	4
d	**e**	**f**
8	9	1

4

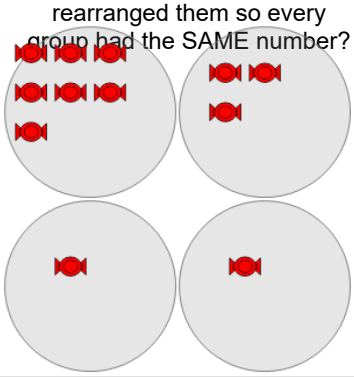

How many red candies would be in each group if you rearranged them so every group had the SAME number?

a	b	c
8	2	7
d	**e**	**f**
6	3	1

5

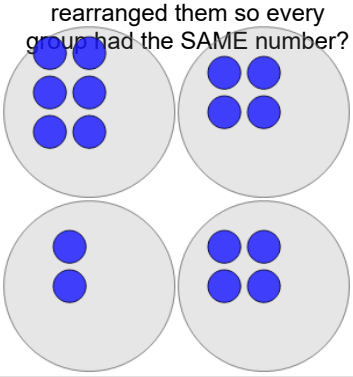

How many blue circles would be in each group if you rearranged them so every group had the SAME number?

a	b	c
1	0	4
d	**e**	**f**
7	5	6

6

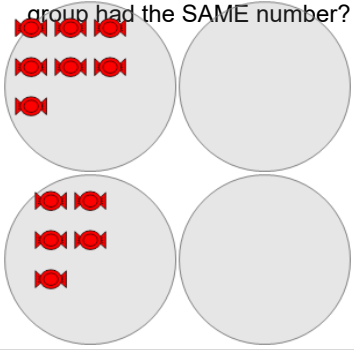

How many red candies would be in each group if you rearranged them so every group had the SAME number?

a	b	c
3	2	5
d	**e**	**f**
1	4	6

7

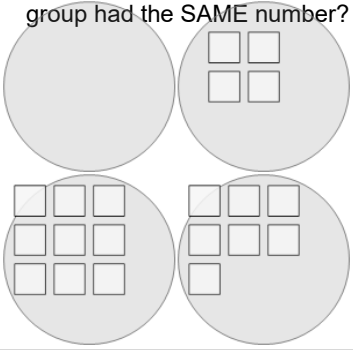

How many white squares would be in each group if you rearranged them so every group had the SAME number?

a	b	c
10	7	5
d	**e**	**f**
2	1	3

©Mobius Math Club