Mobius Math Academy Name:_____

Math worksheet on *'Statistics - Mode - Pictures to Concept (Level 1)'*. Part of a broader unit on *'Probability and Statistics - Mean, Median, and Mode Intro'*

Learn online:

app.mobius.academy/math/units/probability_and_statistics_mean_median_mode_intr

1

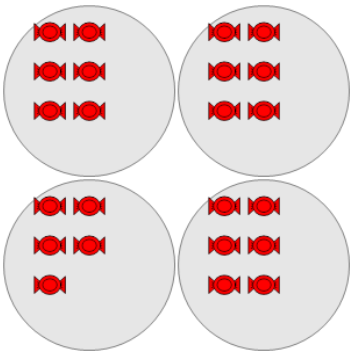

What number of red candies occurs most OFTEN?

a 9	**b** 4	**c** 1
d 6	**e** 10	**f** 11

2

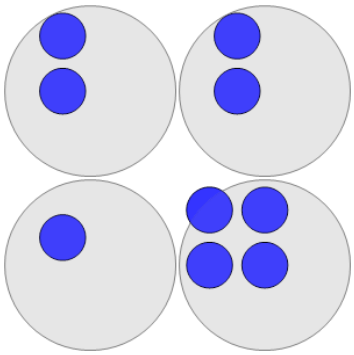

What number of blue circles occurs most OFTEN?

a 1	**b** 3	**c** 2
d 5	**e** 6	**f** 0

3

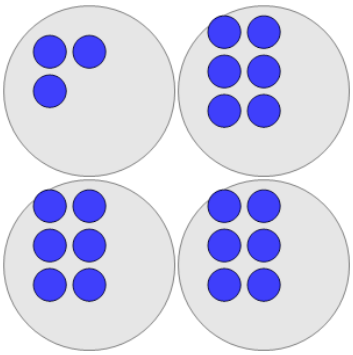

What number of blue circles occurs most OFTEN?

a 2	**b** 6	**c** 5
d 10	**e** 0	**f** 8

4

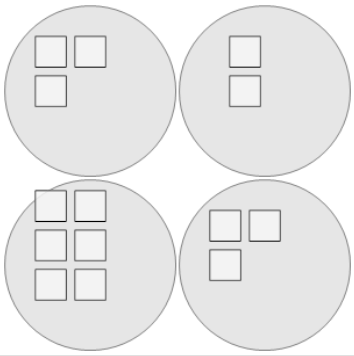

What number of white squares occurs most OFTEN?

a 1	**b** 2	**c** 0
d 3	**e** 8	**f** 5

5

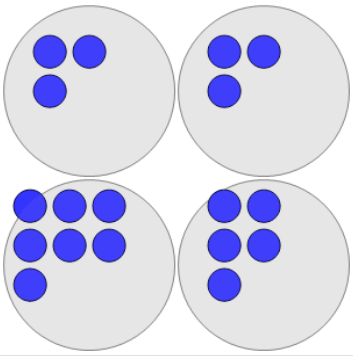

What number of blue circles occurs most OFTEN?

a 1	**b** 2	**c** 4
d 5	**e** 3	**f** 8

6

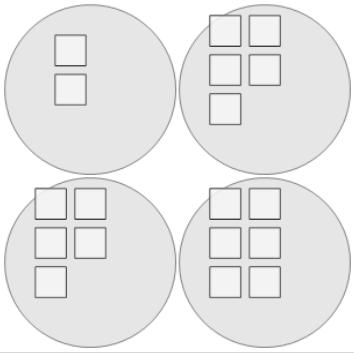

What number of white squares occurs most OFTEN?

a 6	**b** 0	**c** 7
d 9	**e** 3	**f** 5

7

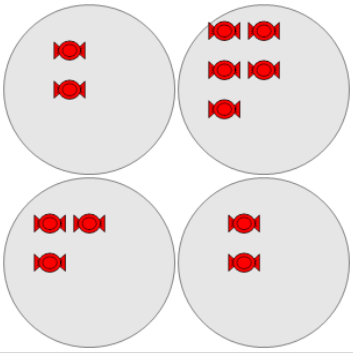

What number of red candies occurs most OFTEN?

a 6	**b** 4	**c** 3
d 5	**e** 0	**f** 2

©Mobius Academy Math learning portal. Enrichment classes. Tutoring. Math games to engage kids. (mobius.academy)