Mobius Math Academy Name:_____

Math worksheet on *'Time - Telling - Minute to Minute Hand (One Minutes) (Level 1)'*. Part of a broader unit on *'Time - Telling - Intro'*

Learn online: app.mobius.academy/math/units/time_telling_intro/

1 Which clock shows this number of minutes? 56 minutes

a

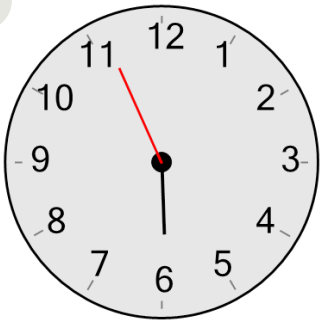

b

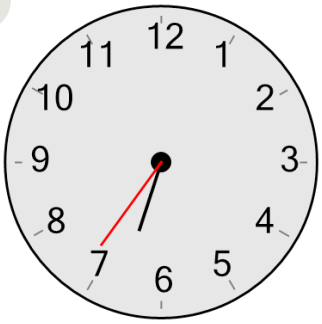

2 Which clock shows this number of minutes? 0 minutes

a

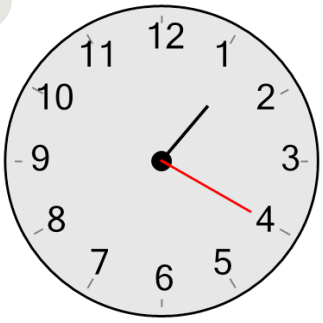

b

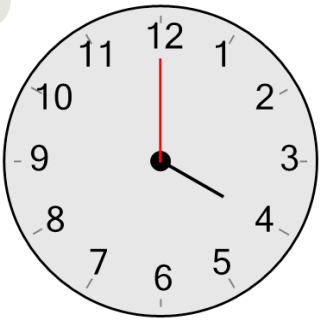

3 Which clock shows this number of minutes? 47 minutes

a

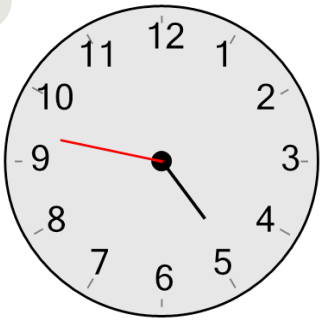

b

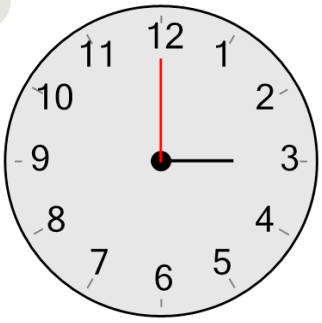

4 Which clock shows this number of minutes? 30 minutes

a

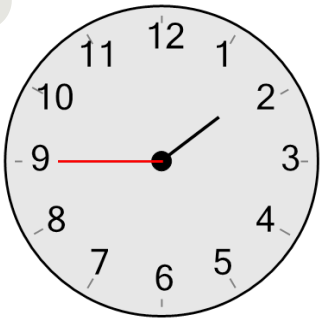

b

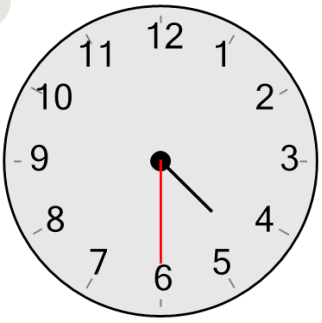

5 Which clock shows this number of minutes? 25 minutes

a

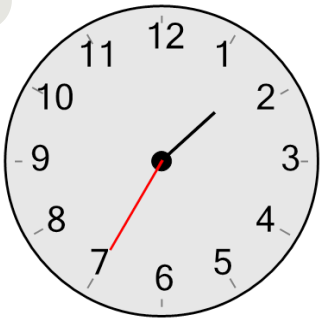

b

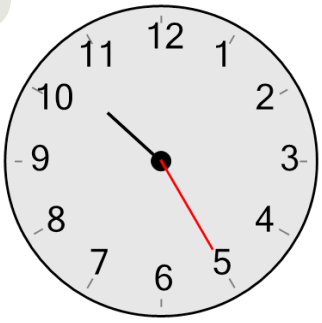

6 Which clock shows this number of minutes? 46 minutes

a

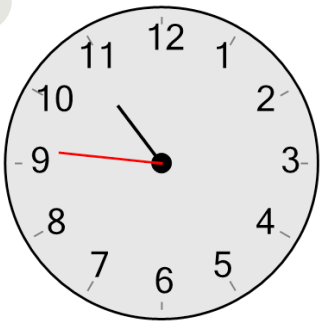

b

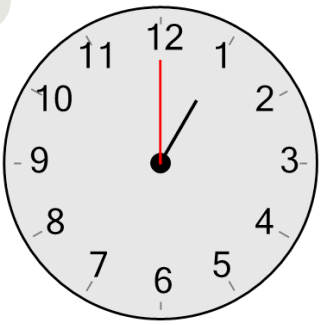

7 Which clock shows this number of minutes? 59 minutes

a

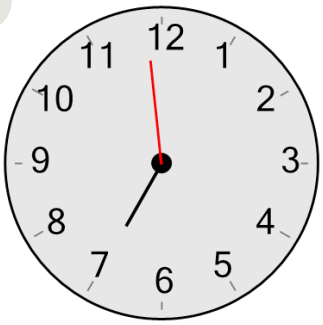

b

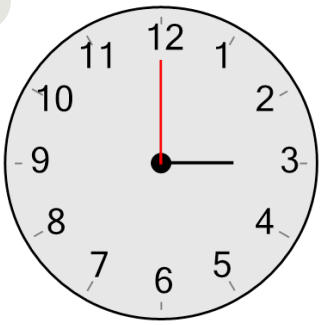

©Mobius Academy