Mobius Math Academy Name:_____

Math worksheet on *'Time - Telling - Digital to Clock - Half Hours (Level 1)'*. Part of a broader unit on *'Time - Telling - Intro'*

Learn online: app.mobius.academy/math/units/time_telling_intro/

1 Which clock shows the time indicated 3:30

a

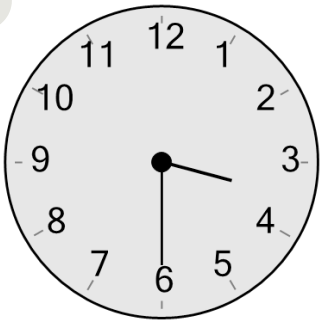

b

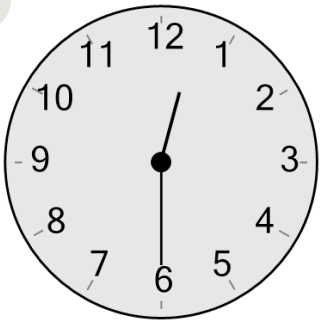

2 Which clock shows the time indicated 12:00

a

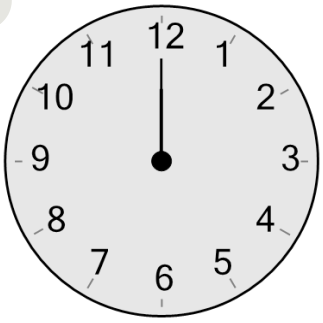

b

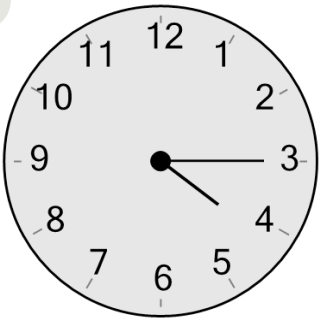

3 Which clock shows the time indicated 4:30

a

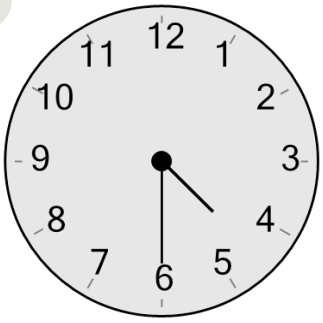

b

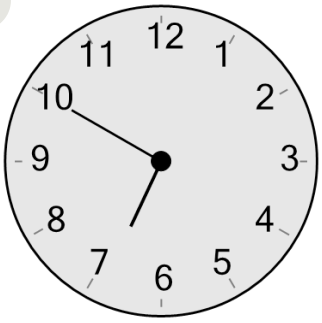

4 Which clock shows the time indicated 4:00

a

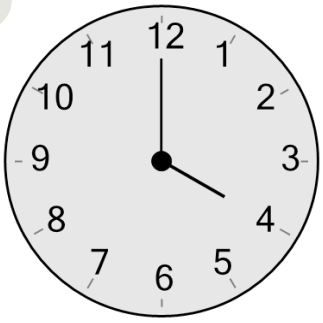

b

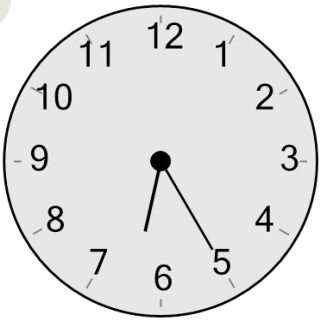

5 Which clock shows the time indicated 5:30

a

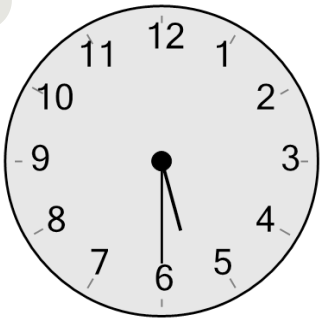

b

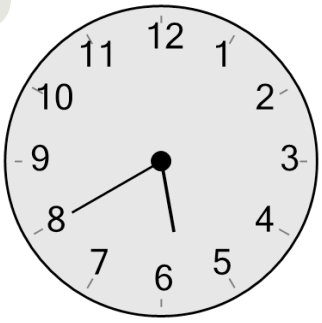

6 Which clock shows the time indicated 6:30

a

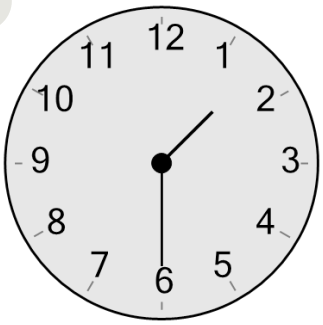

b

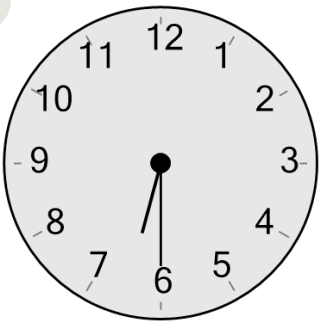

7 Which clock shows the time indicated 11:30

a

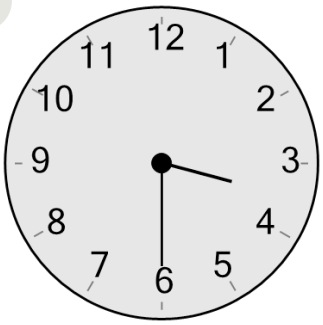

b

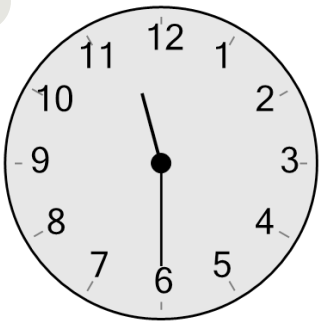

©Mobius Academy Math learning portal. Enrichment classes. Tutoring. Math games to engage kids. (mobius.academy)