Mobius Math Academy Name:_____

Math worksheet on *'Time - Telling - Words (Plain) to Clock - Five Minutes (Level 1)'*. Part of a broader unit on *'Time - Telling - Intro'*

Learn online: app.mobius.academy/math/units/time_telling_intro/

1 Which clock shows the time indicated: nine forty

a

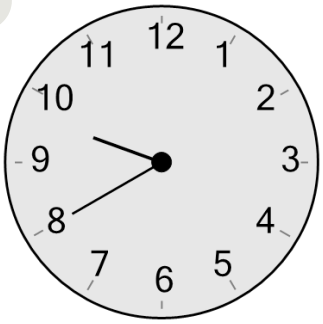

b

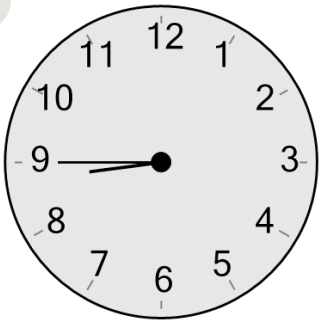

2 Which clock shows the time indicated: ten forty

a

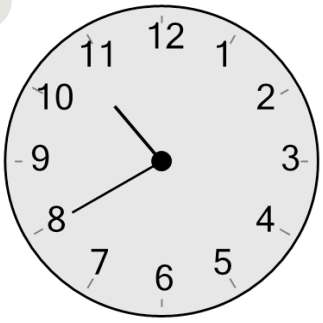

b

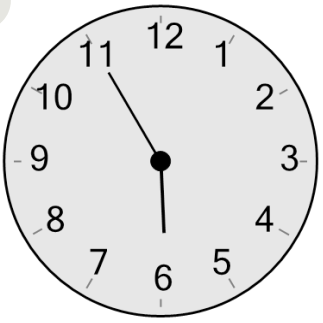

3 Which clock shows the time indicated: six fifteen

a

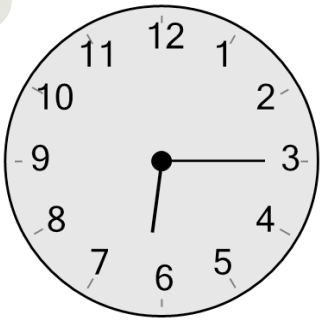

b

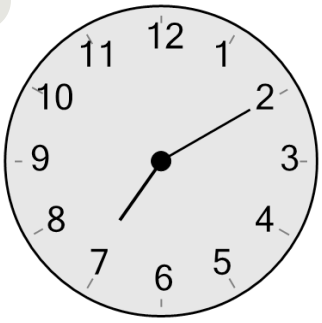

4 Which clock shows the time indicated: eleven forty

a

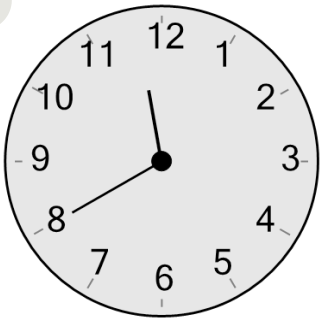

b

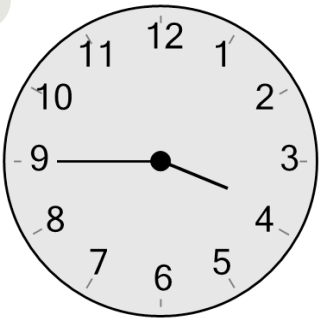

5 Which clock shows the time indicated: nine oh five

a

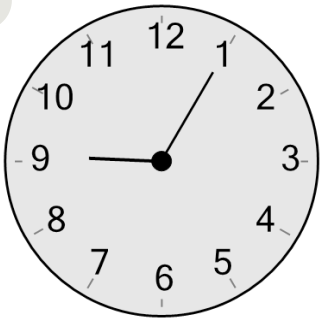

b

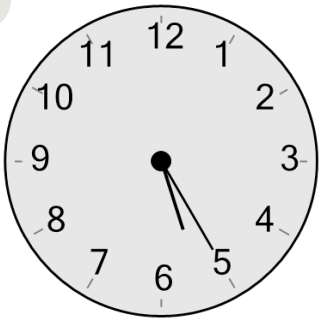

6 Which clock shows the time indicated: three fifty

a

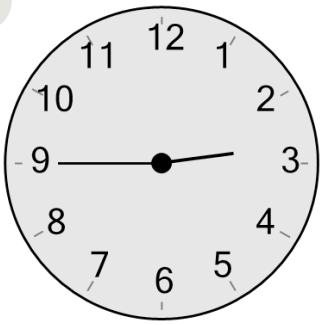

b

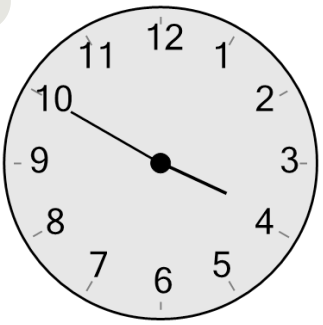

7 Which clock shows the time indicated: eight forty-five

a

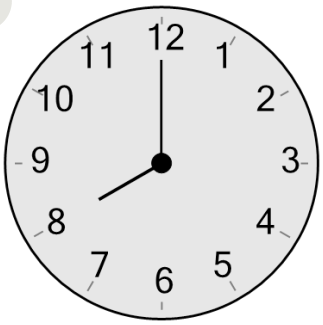

b

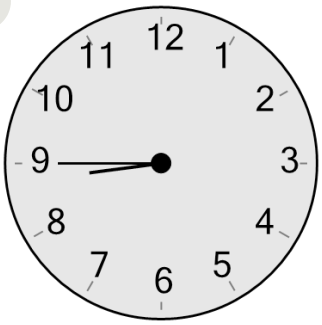

©Mobius Academy