Mobius Math Academy Name:_____

Math worksheet on *'Time - Telling - Words (Plain) to Clock - Full Hours (Level 1)'*. Part of a broader unit on *'Time - Telling - Intro'*

Learn online: app.mobius.academy/math/units/time_telling_intro/

1 Which clock shows the time indicated — three o'clock

a

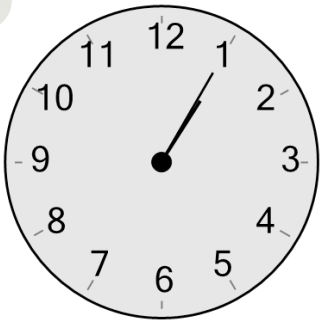

b

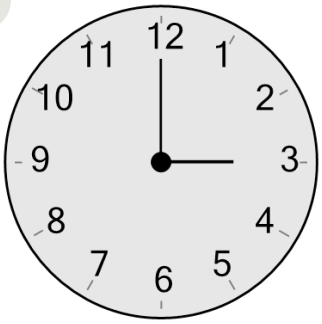

2 Which clock shows the time indicated — nine o'clock

a

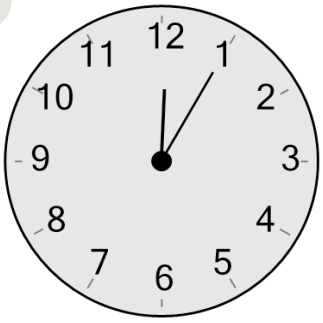

b

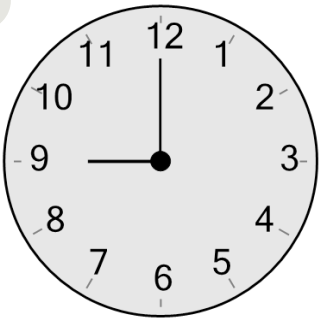

3 Which clock shows the time indicated — one o'clock

a

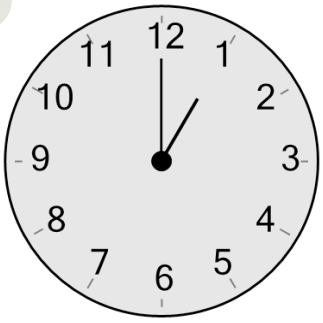

b

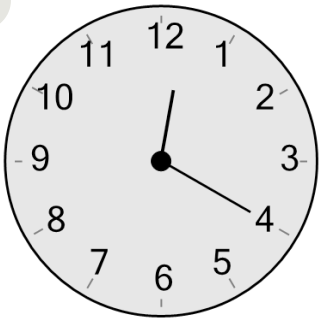

4 Which clock shows the time indicated — seven o'clock

a

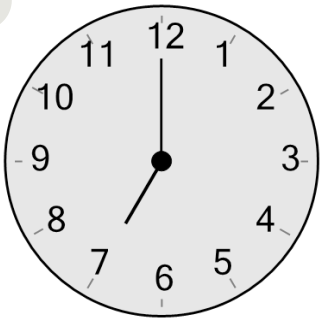

b

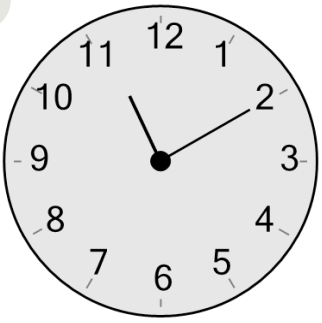

5 Which clock shows the time indicated — eleven o'clock

a

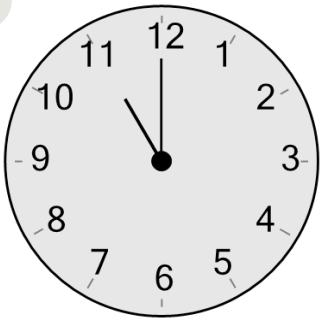

b

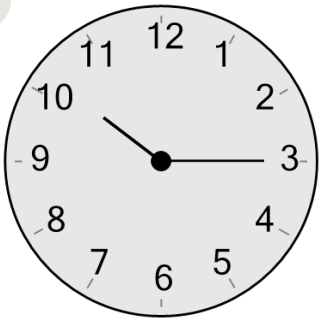

6 Which clock shows the time indicated — eight o'clock

a

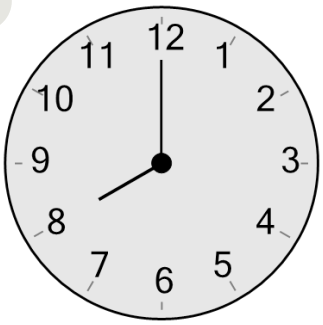

b

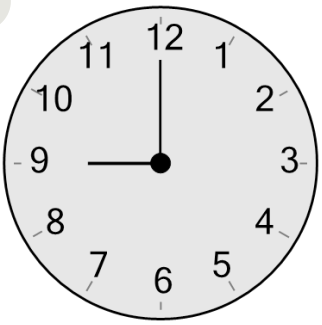

7 Which clock shows the time indicated — five o'clock

a

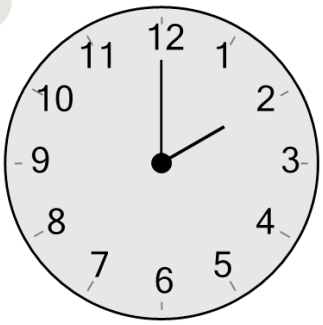

b

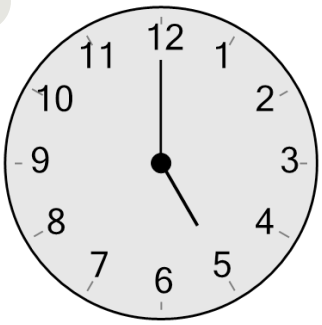

©Mobius Academy Math learning portal. Enrichment classes. Tutoring. Math games to engage kids. (mobius.academy)