Math worksheet on *'Trigonometry - Labeling of Sides (Level 1)'*. Part of a broader unit on *'Trigonometry Foundations'*

Learn online: app.mobius.academy/math/units/trigonometry_foundations/

1

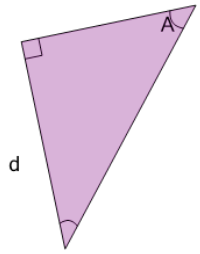

Name the side labeled 'd' with respect to angle 'A'

a Opposite	**b** Adjacent
c Hypotenuse	

2

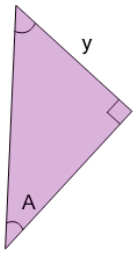

Name the side labeled 'y' with respect to angle 'A'

a Opposite	**b** Adjacent
c Hypotenuse	

3

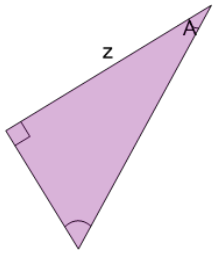

Name the side labeled 'z' with respect to angle 'A'

a Hypotenuse	**b** Opposite
c Adjacent	

4

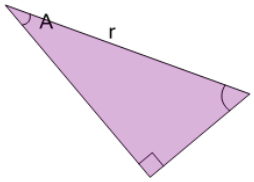

Name the side labeled 'r' with respect to angle 'A'

a Hypotenuse	**b** Opposite
c Adjacent	

5

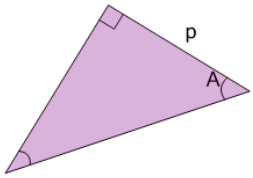

Name the side labeled 'p' with respect to angle 'A'

a Opposite	**b** Adjacent
c Hypotenuse	

6

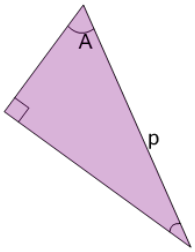

Name the side labeled 'p' with respect to angle 'A'

a Opposite	**b** Adjacent
c Hypotenuse	

7

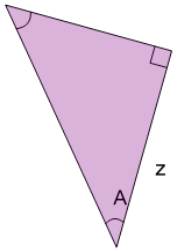

Name the side labeled 'z' with respect to angle 'A'

a Hypotenuse	**b** Opposite
c Adjacent	

©Mobius Math Club